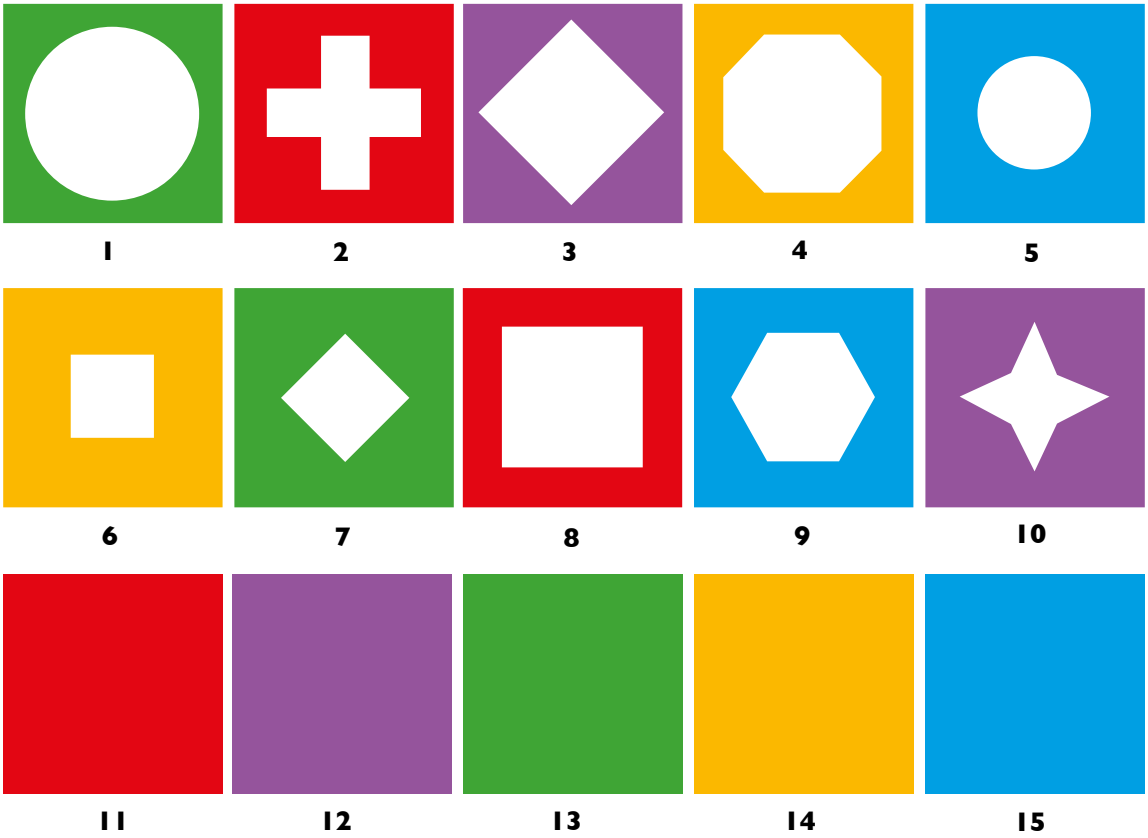

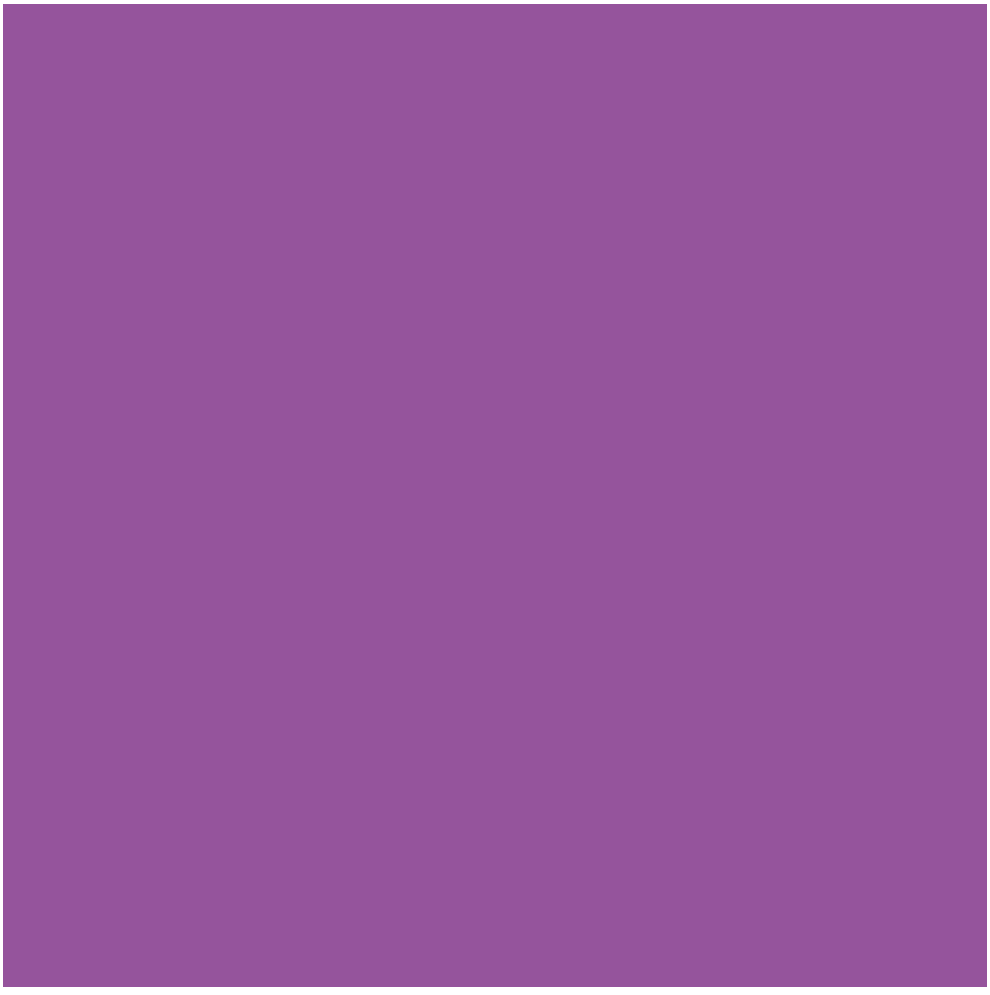

12

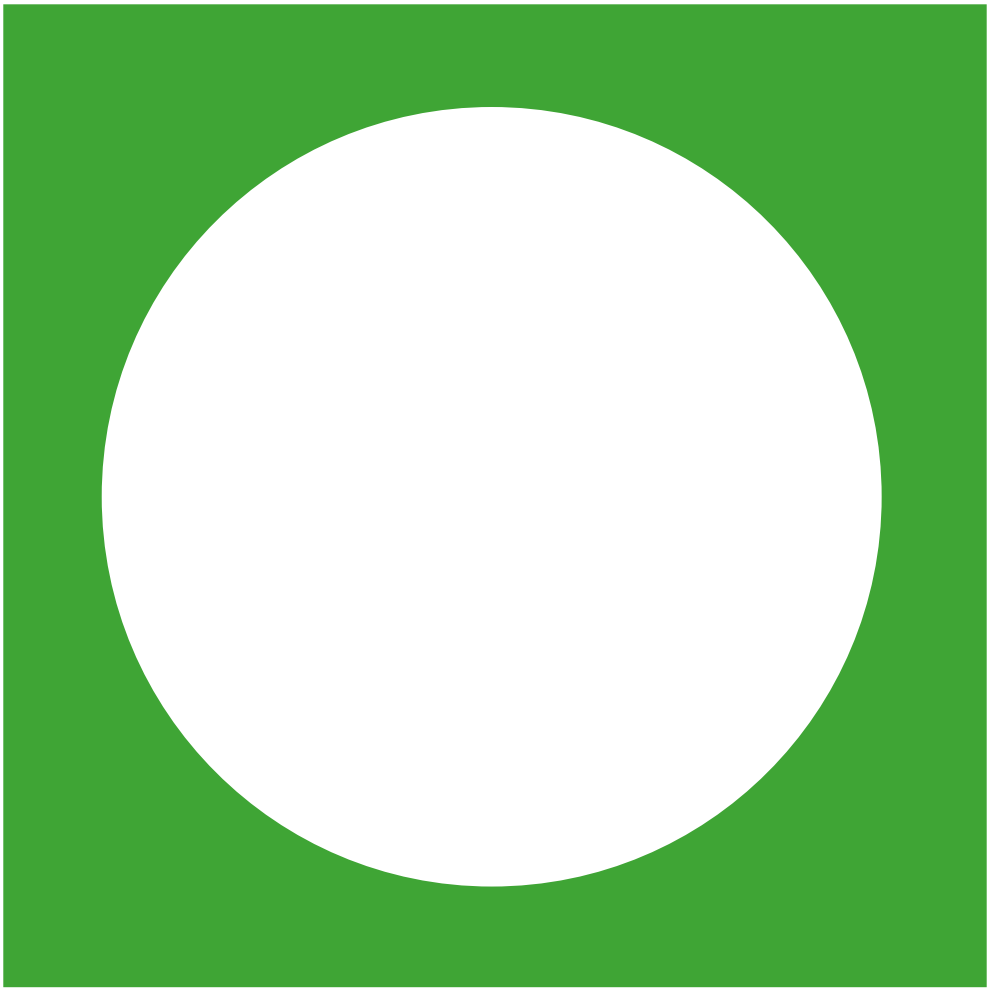

1

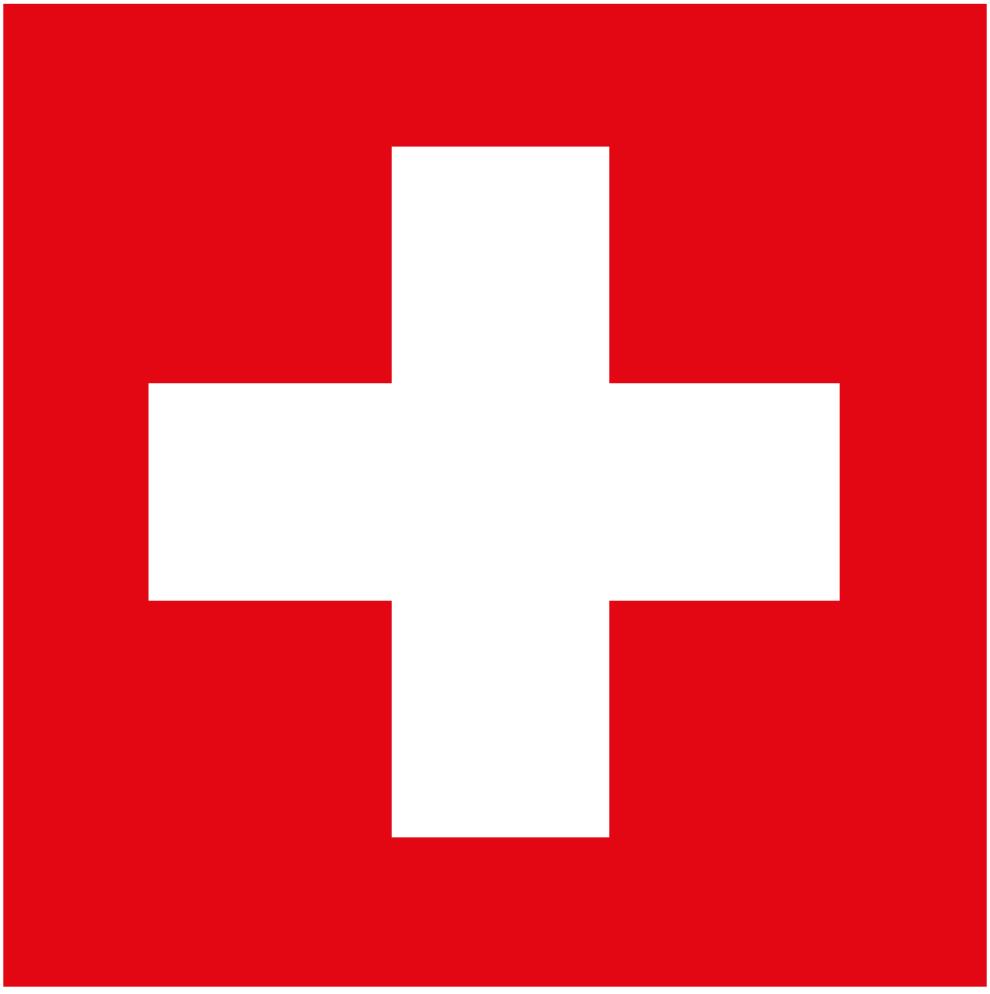

2

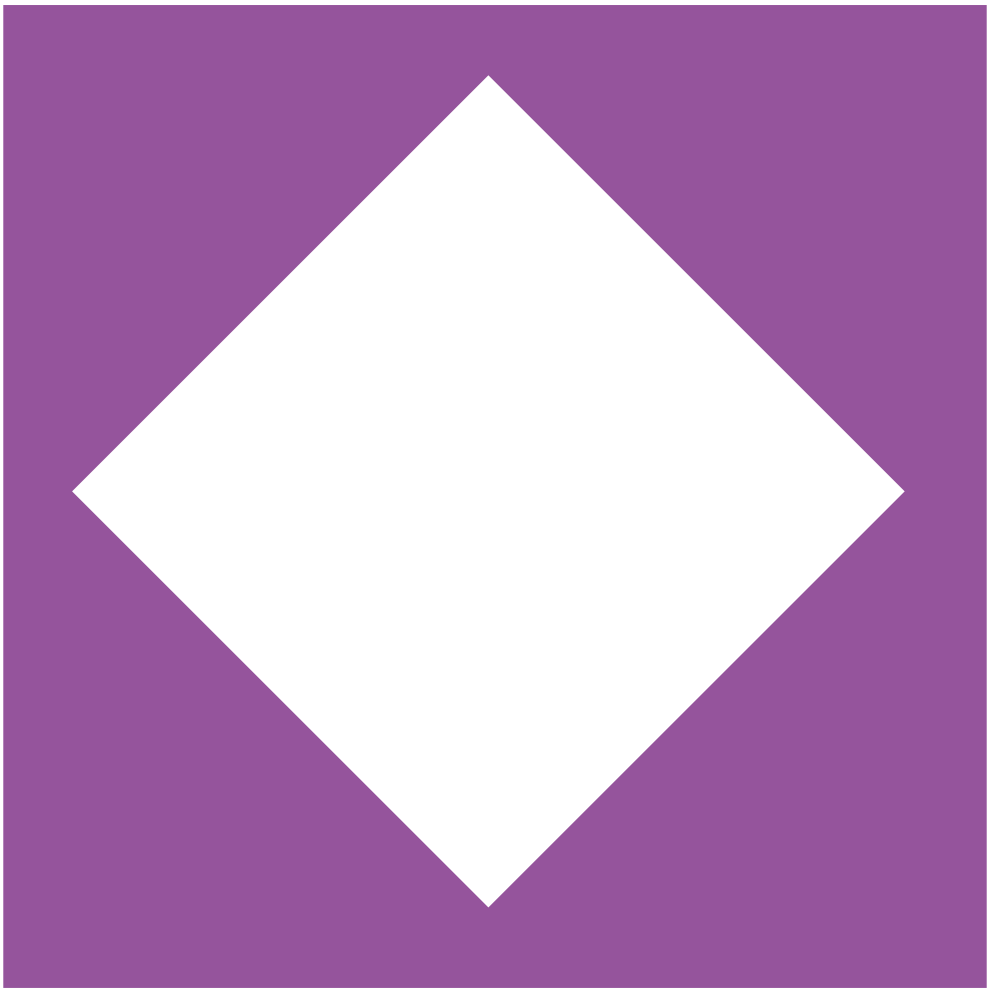

3

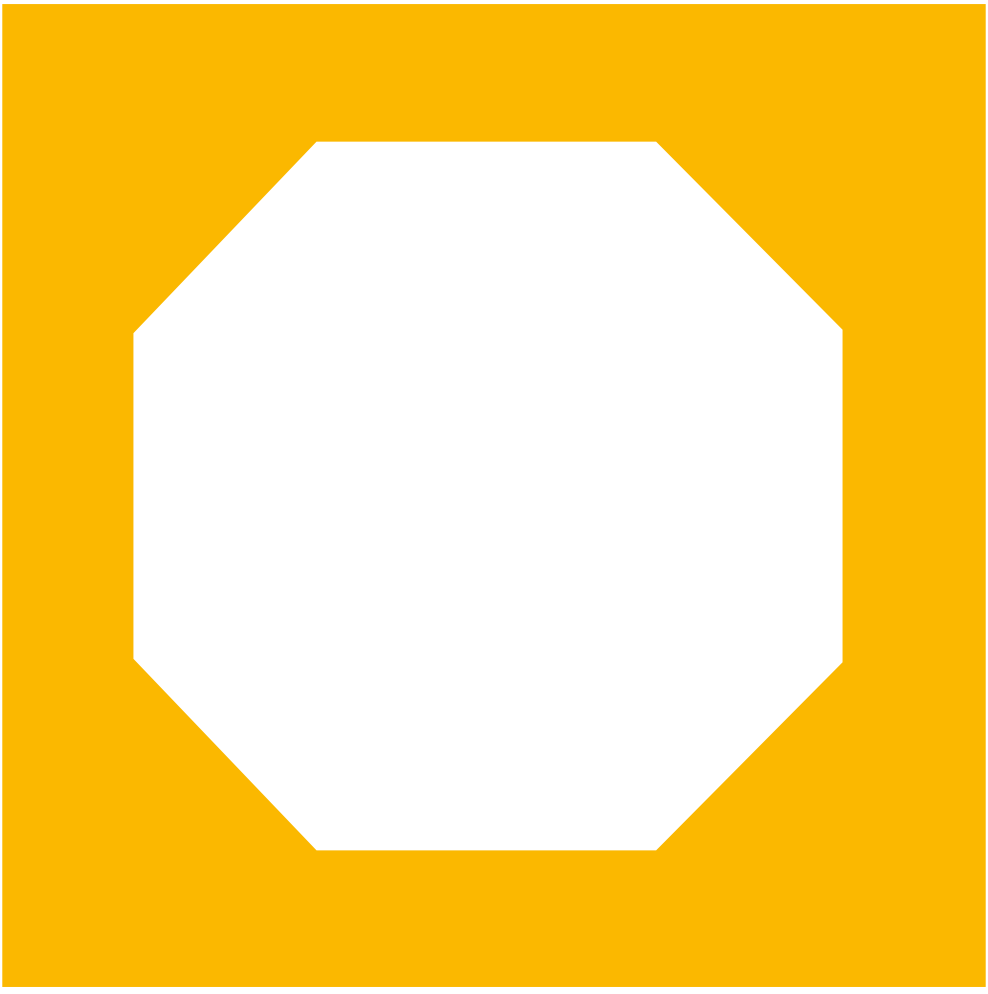

4

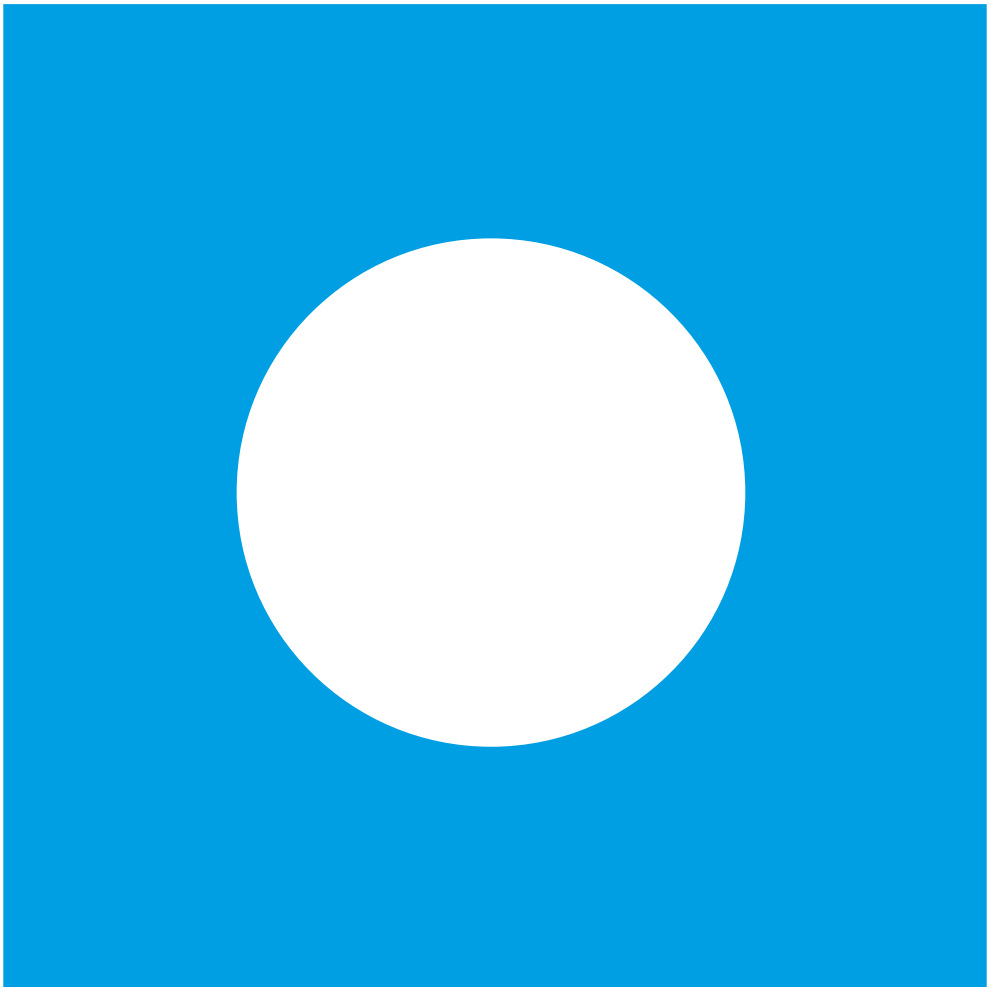

5

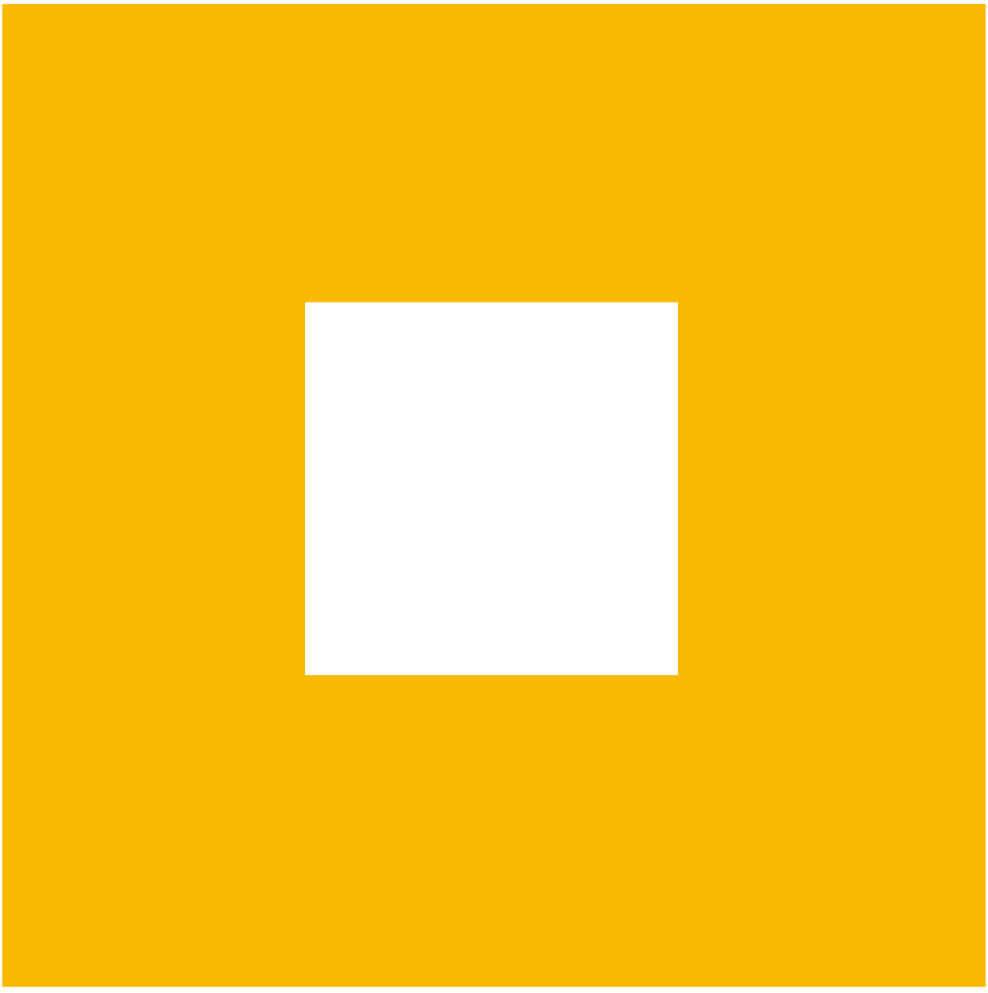

6

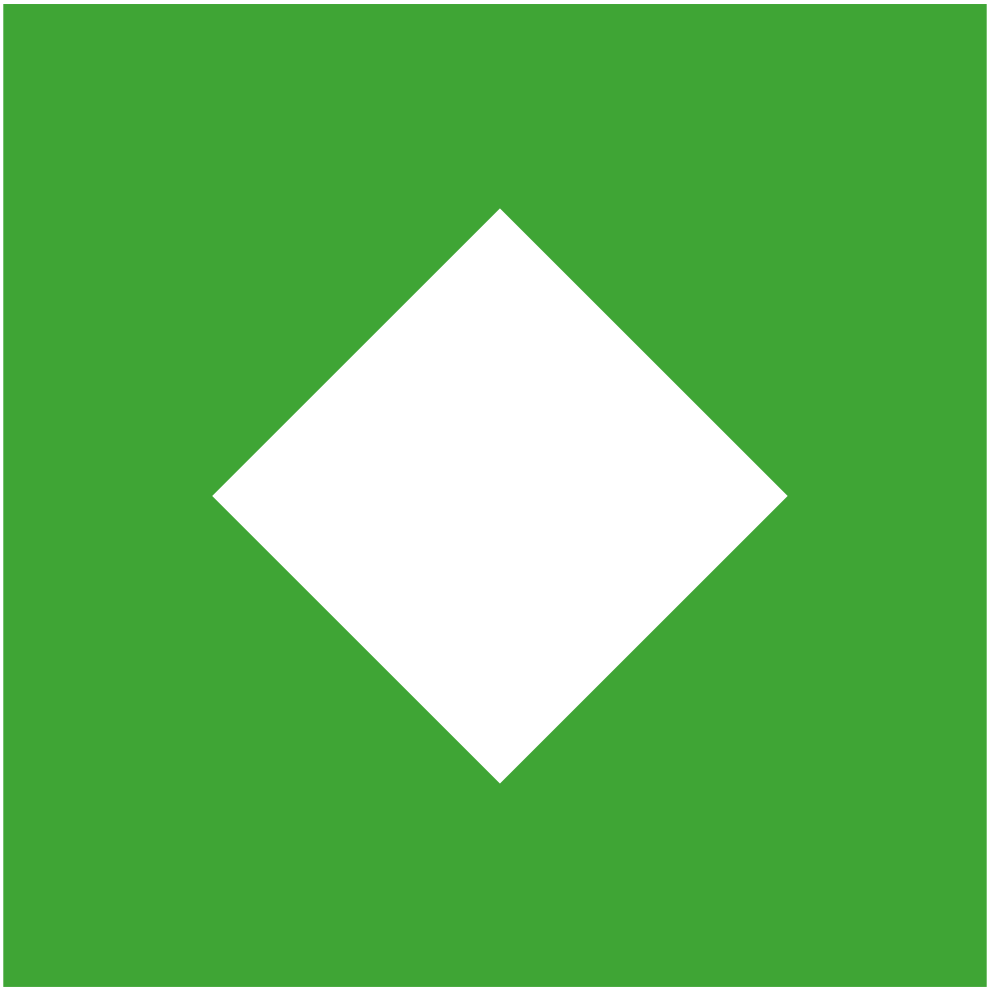

7

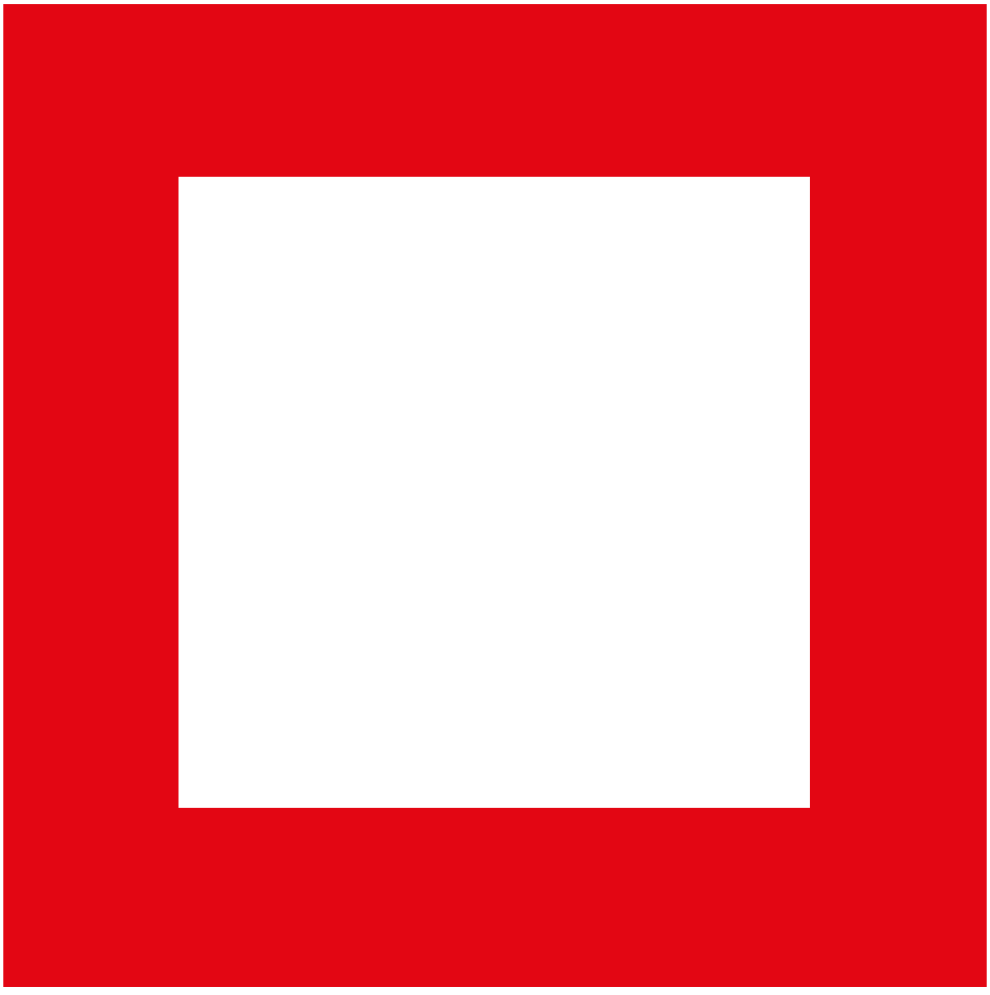

8

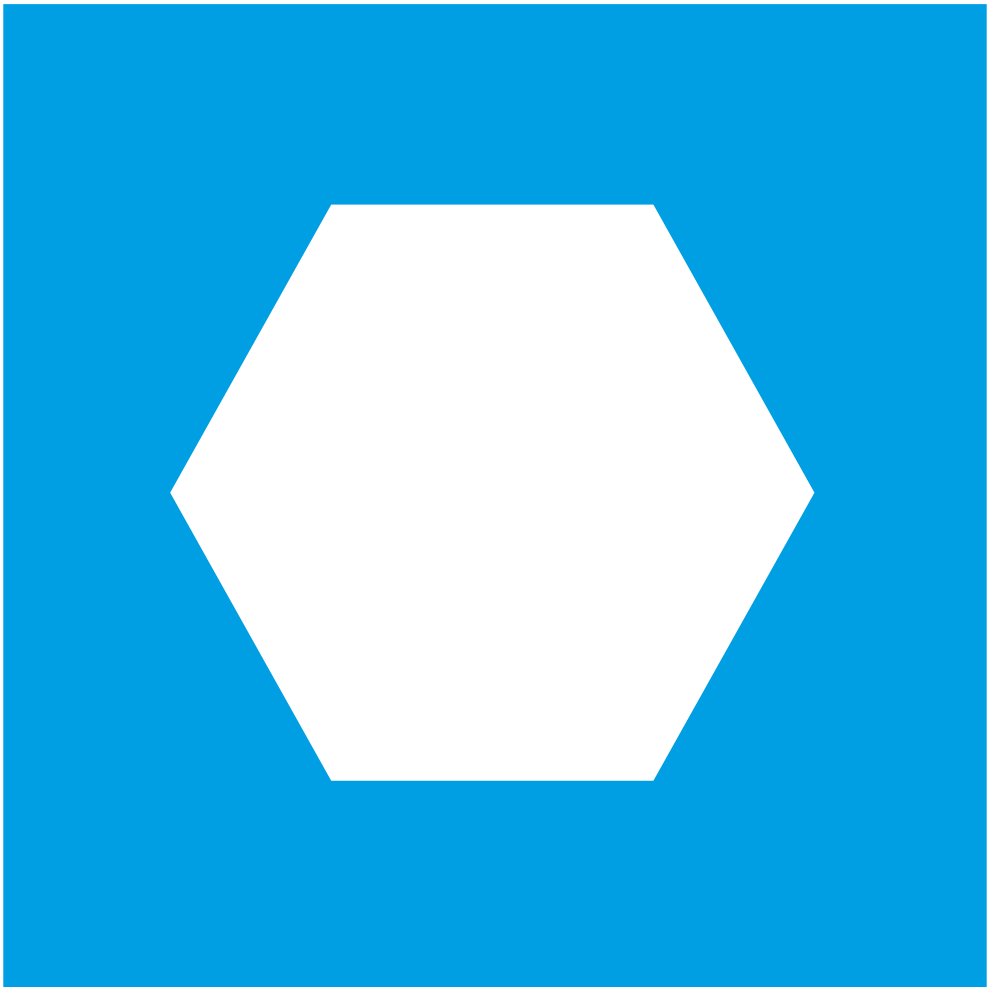

9

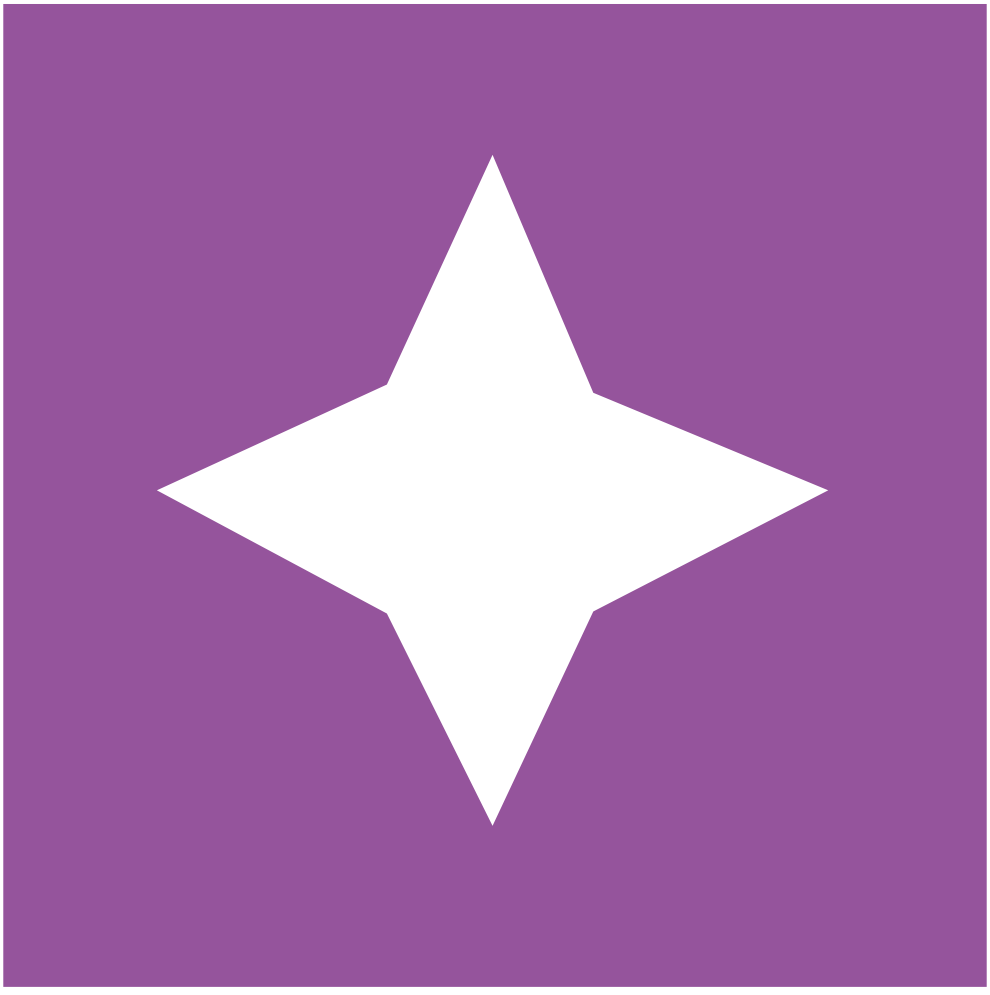

10

11

13

14

15

Presentare all'allievo le SAGOME. Chiedere di indicare le terne di numeri che hanno permesso la loro costruzione

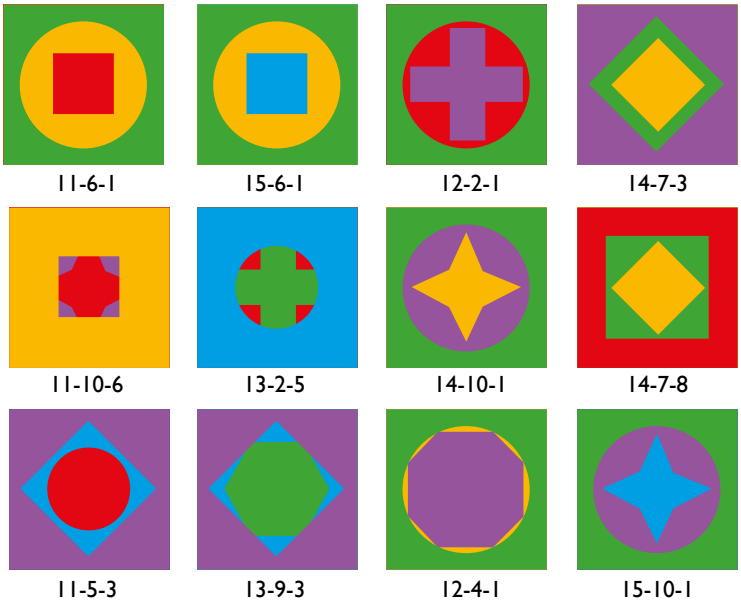

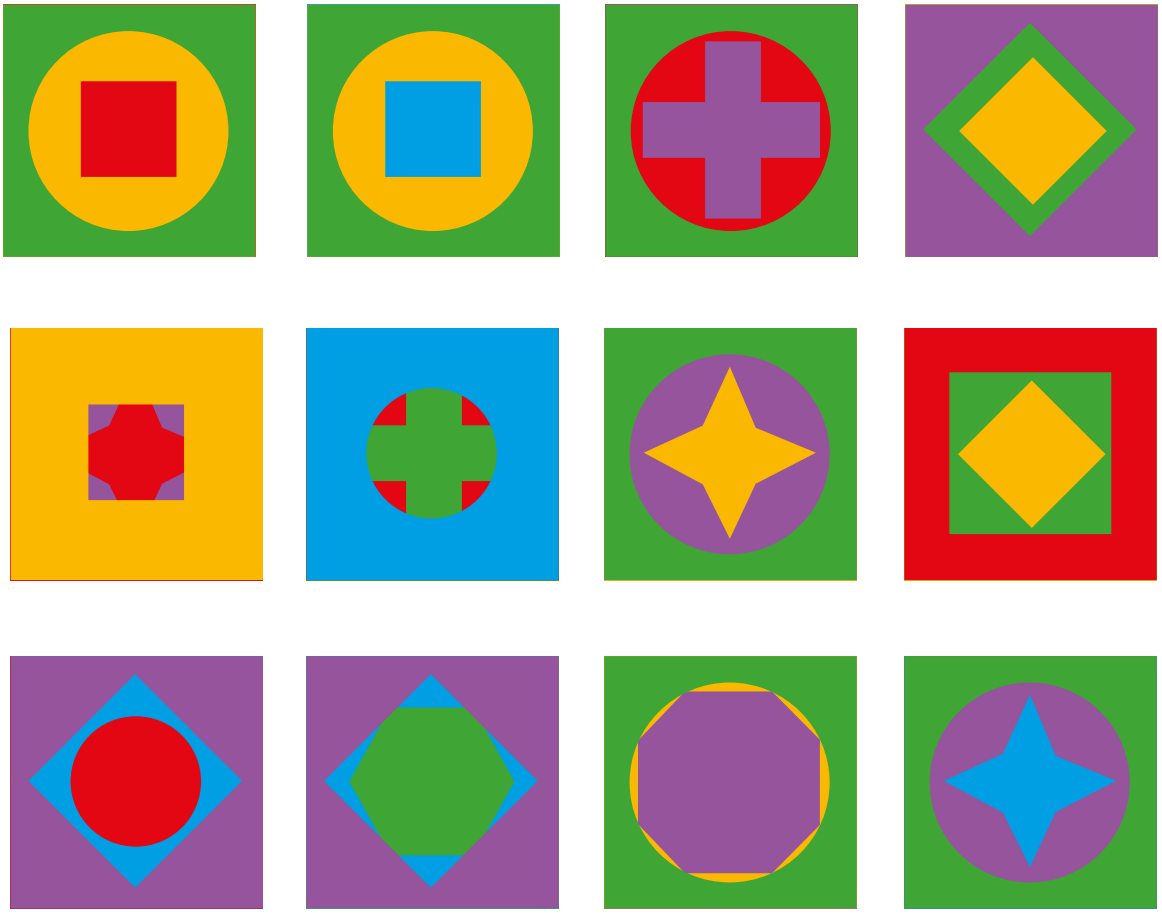

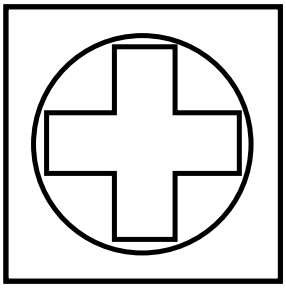

Dare dei modelli “bianchi” di nuove SAGOME e chiedere all’allievo di colorarle seguendo le indicazioni numeriche.

1-2-14

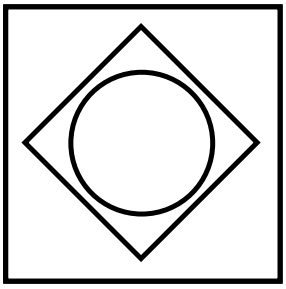

3-5-13

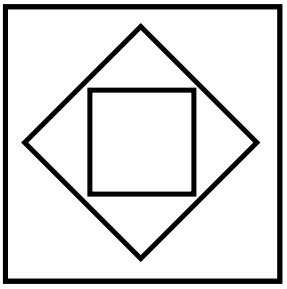

3-6-11

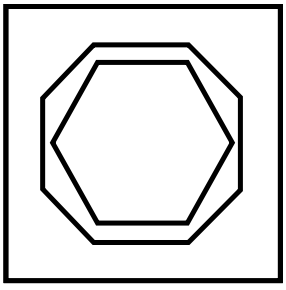

4-9-12

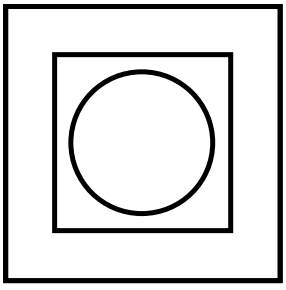

8-5-11

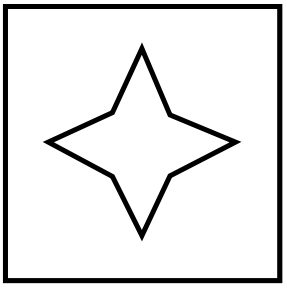

10-13

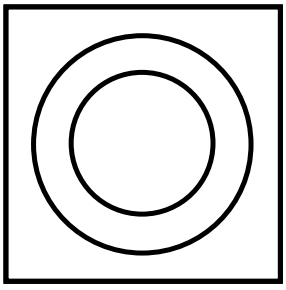

1-5-14

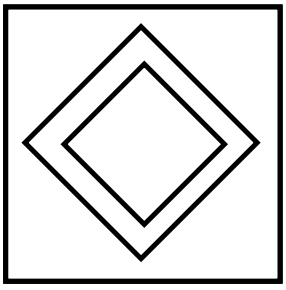

3-7-15

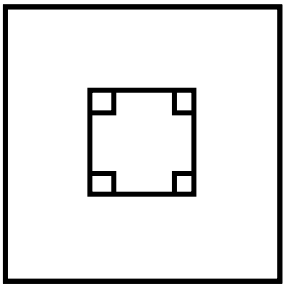

6-2-14

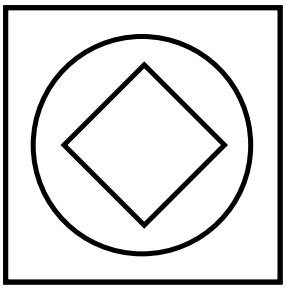

Dare dei modelli "bianchi" di nuove SAGOME e chiedere all'allievo di colorarle seguendo le indicazioni numeriche.

1-7-11

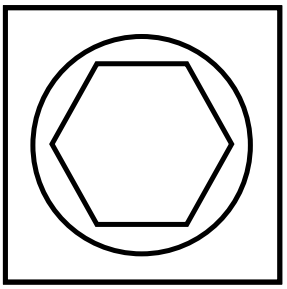

1-9-14

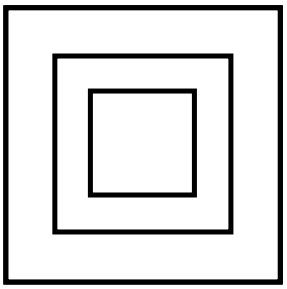

8-6-12

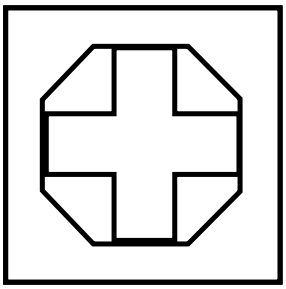

4-2-13

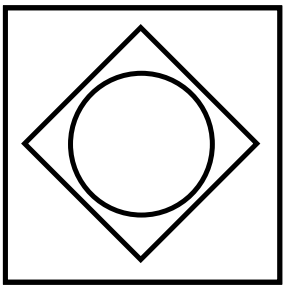

3-5-13

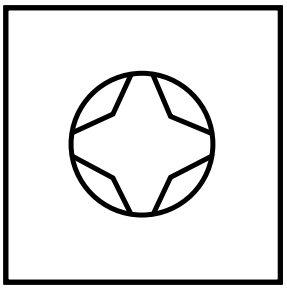

5-10-11

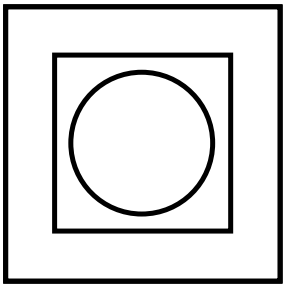

8-5-15

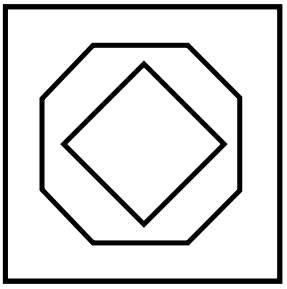

4-7-15

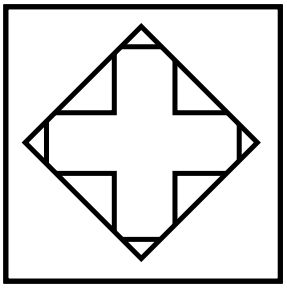

3-2-12