PERCEZIONE VISIVA

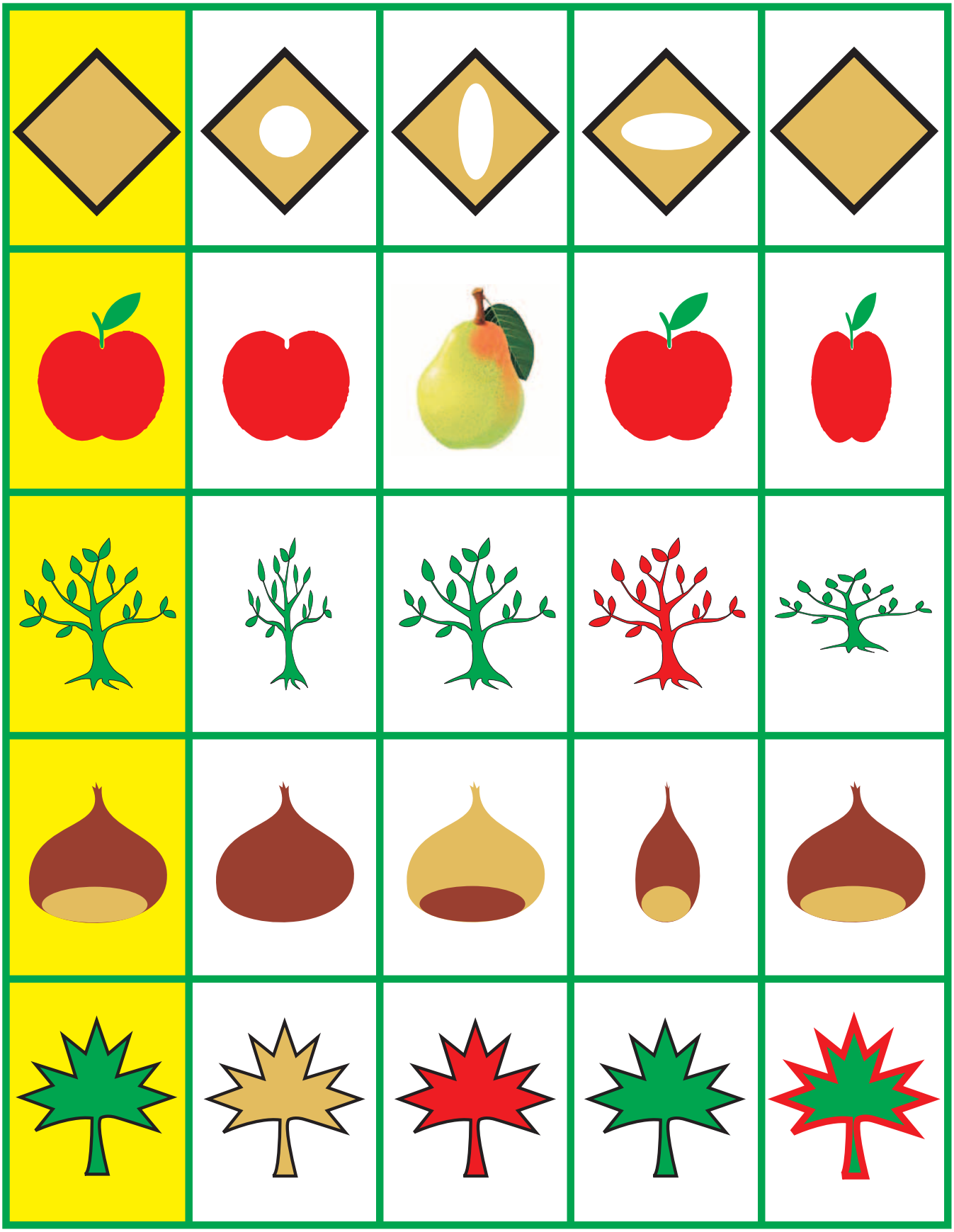

Devi individuare in ogni riga la figura uguale al *campione* situato a sinistra

scheda 1

PERCEZIONE VISIVA

scheda 2

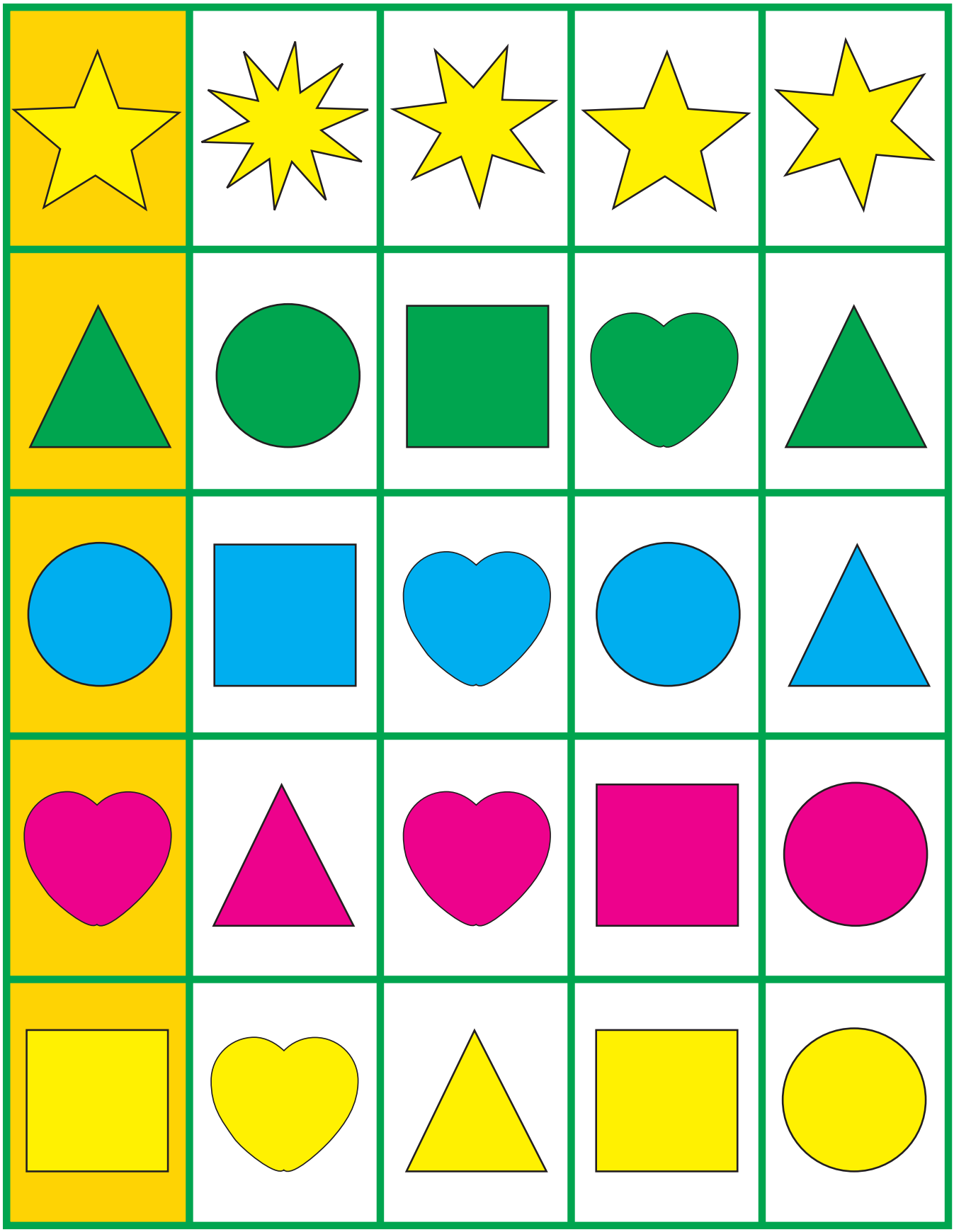

Devi individuare in ogni riga la figura uguale al *campione* situato a sinistra

PERCEZIONE VISIVA

scheda 3

Osserva con attenzione le diverse coppie di figure. Nella figura di sinistra numera le parti in cui essa è suddivisa. In quella di destra colora ogni parte con un colore diverso.

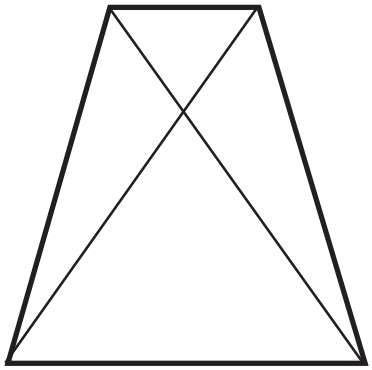

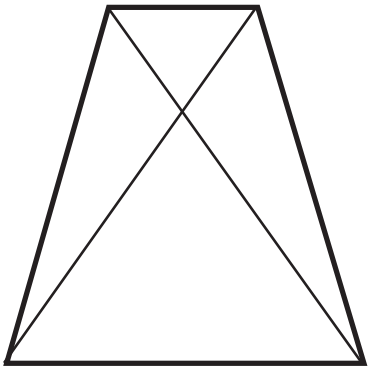

In quante parti è divisa la figura?.....

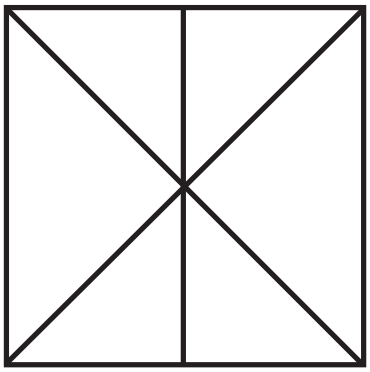

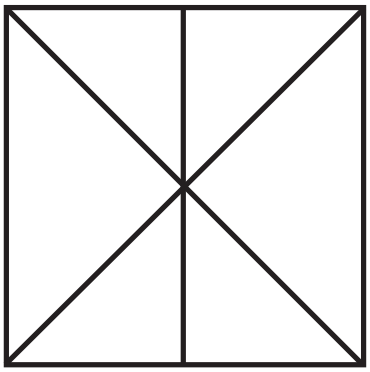

In quante parti è divisa la figura?.....

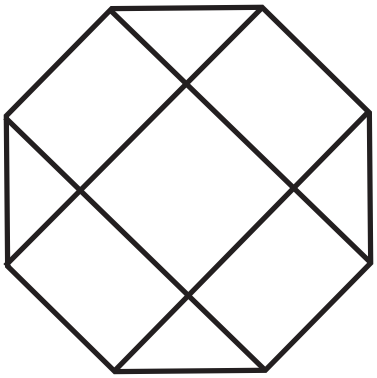

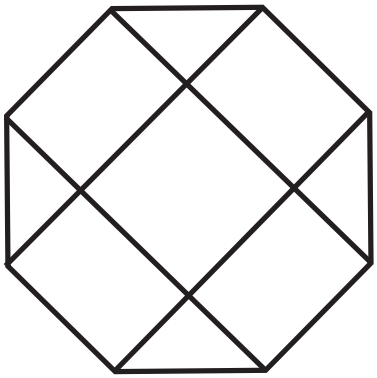

In quante parti è divisa la figura?.....

PERCEZIONE VISIVA

Osserva con attenzione le diverse coppie di figure. Nella figura di sinistra numera le parti in cui essa è suddivisa. In quella di destra colora ogni parte con un colore diverso.

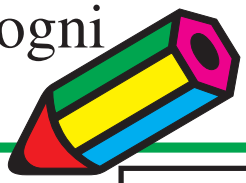

In quante parti è divisa la figura?.....

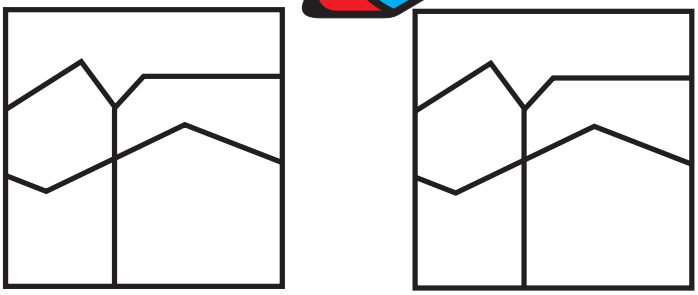

In quante parti è divisa la figura?.....

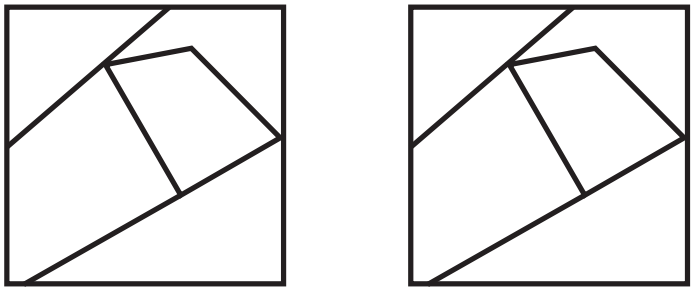

In quante parti è divisa la figura?.....

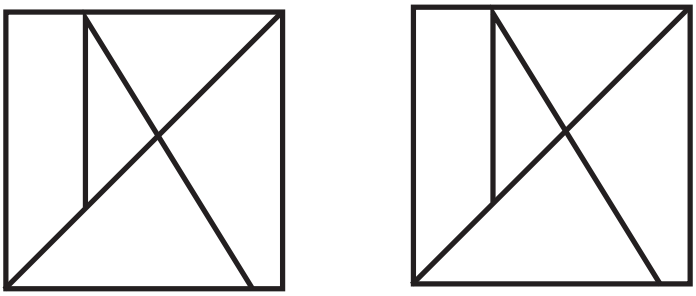

In quante parti è divisa la figura?.....

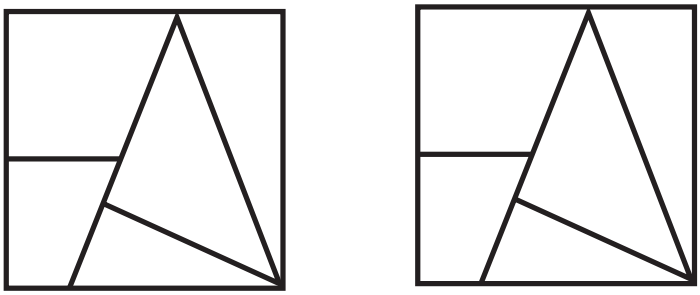

In quante parti è divisa la figura?.....

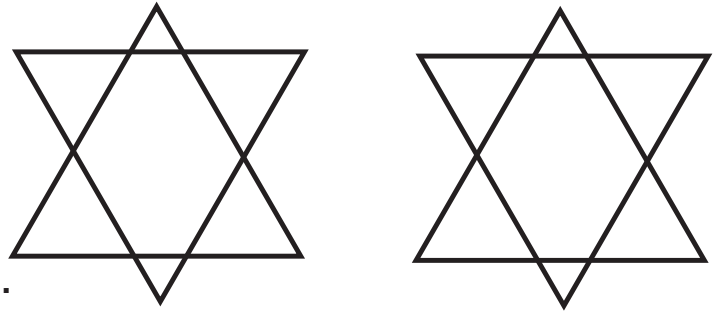

PERCEZIONE VISIVA

Osserva con attenzione le diverse coppie di figure. Nella figura di sinistra numera le parti in cui essa è suddivisa. In quella di destra colora ogni parte con un colore diverso.

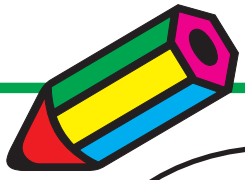

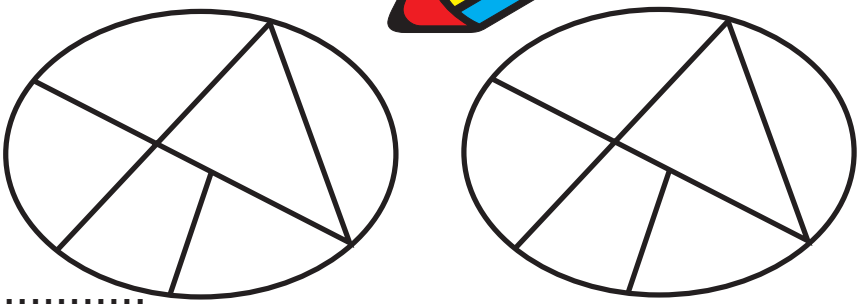

In quante parti è divisa la figura?.....

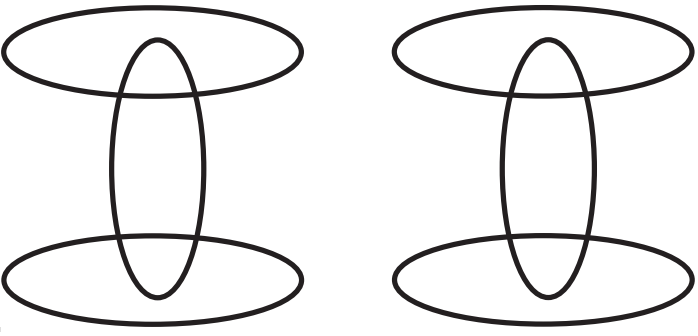

In quante parti è divisa la figura?.....

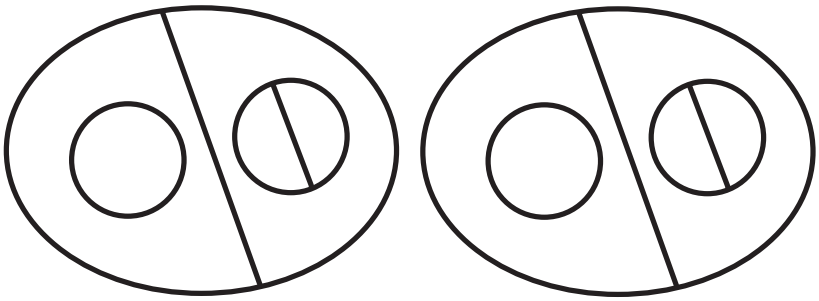

In quante parti è divisa la figura?.....

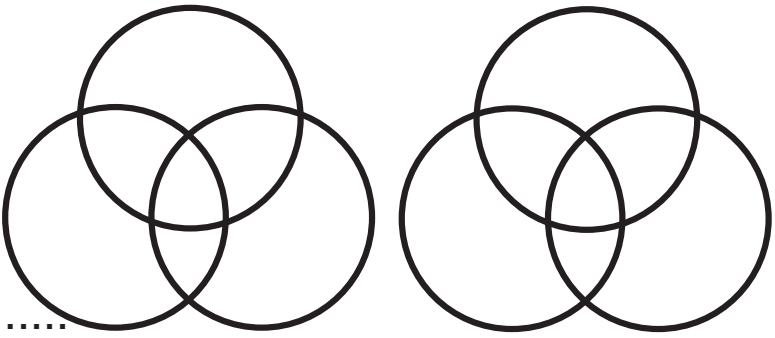

In quante parti è divisa la figura?.....

PERCEZIONE VISIVA

scheda 6

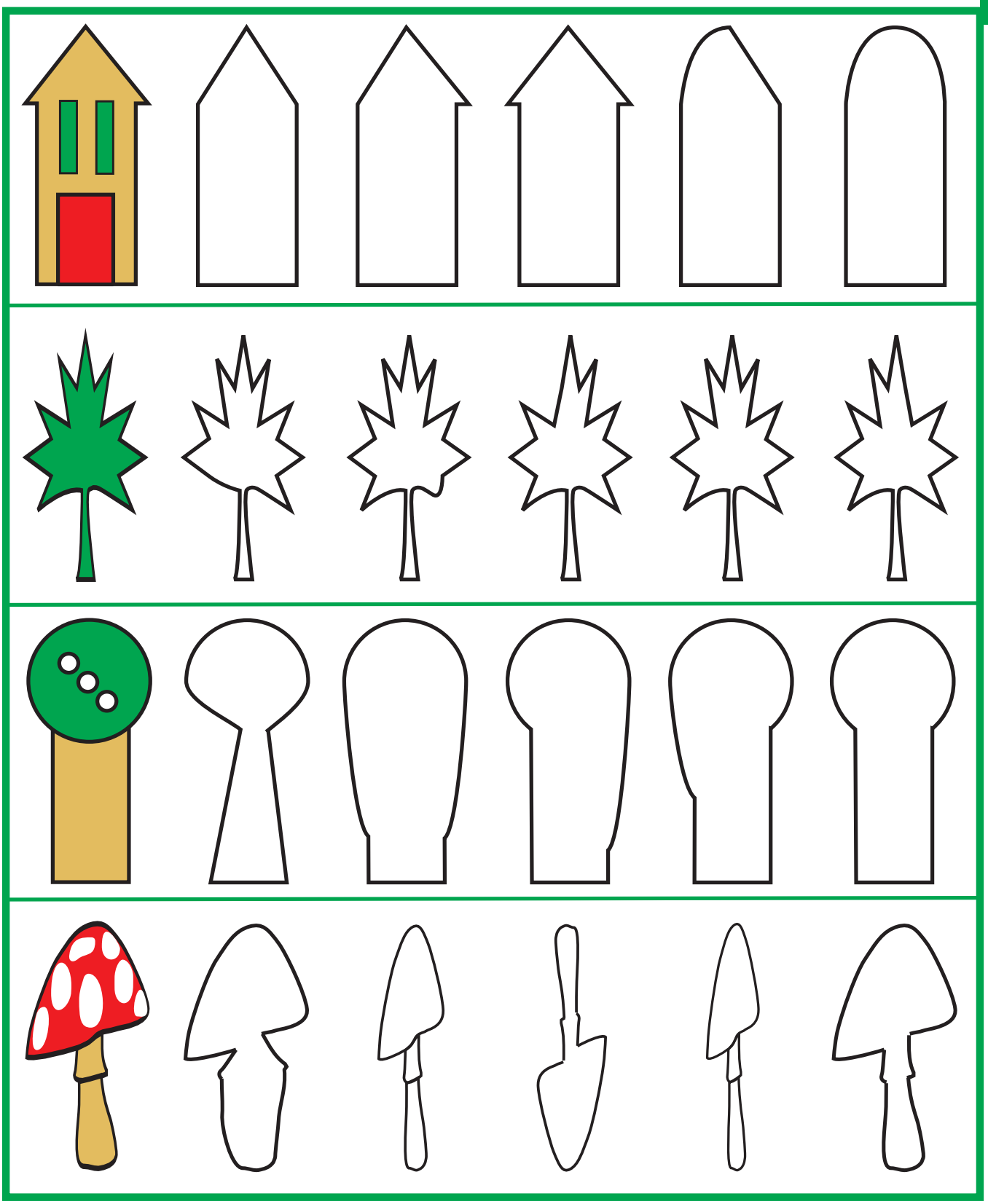

Qual è la forma appropriata per costruire il disegno
a sinistra di ciascuna fila?
Dopo averla individuata, completala.

PERCEZIONE VISIVA

CASETTA

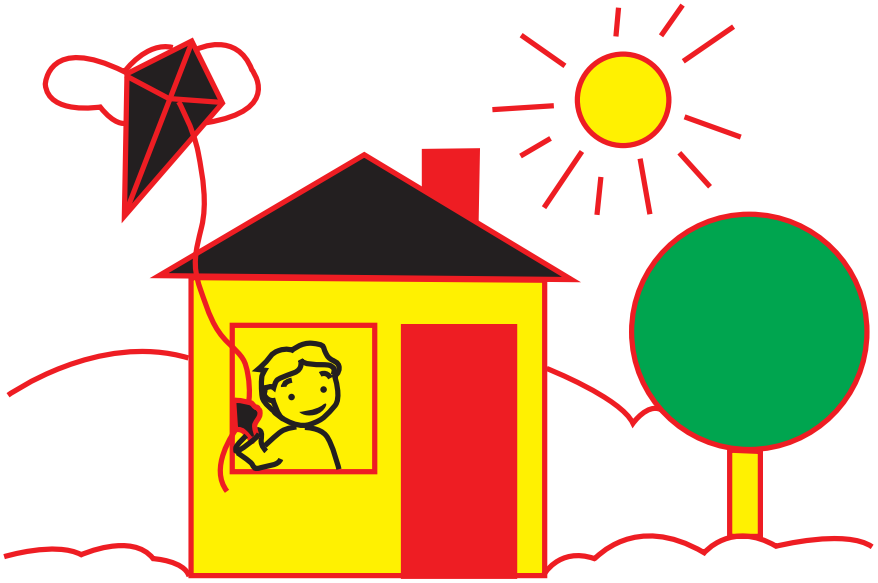

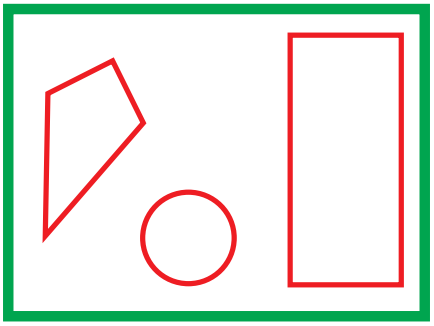

Le figure a lato sono state inserite nel disegno.
Sei capace di trovarle?

PUPAZZO DI NEVE

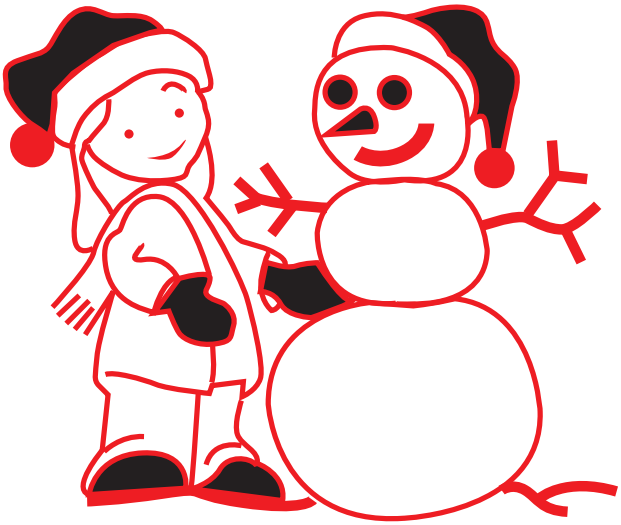

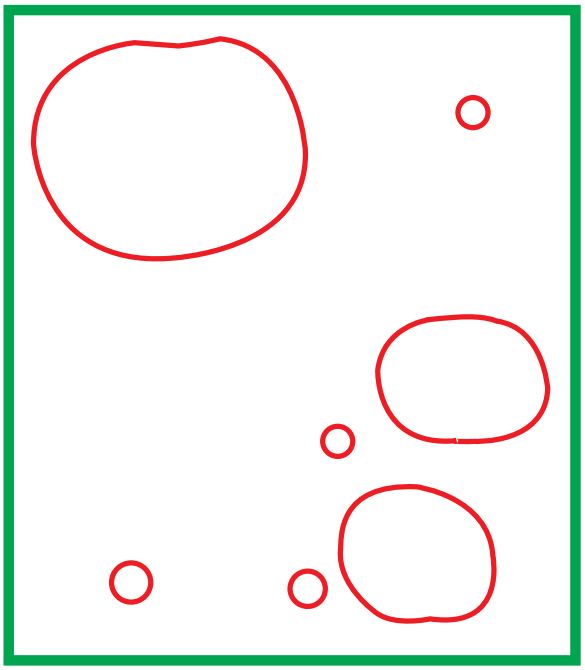

Piera ha costruito un pupazzo di neve.
Quali palle ha usato?

Se necessario ritagliare le figure alla destra dell'immagine, in modo che l'alunno possa operare manualmente.

PERCEZIONE VISIVA

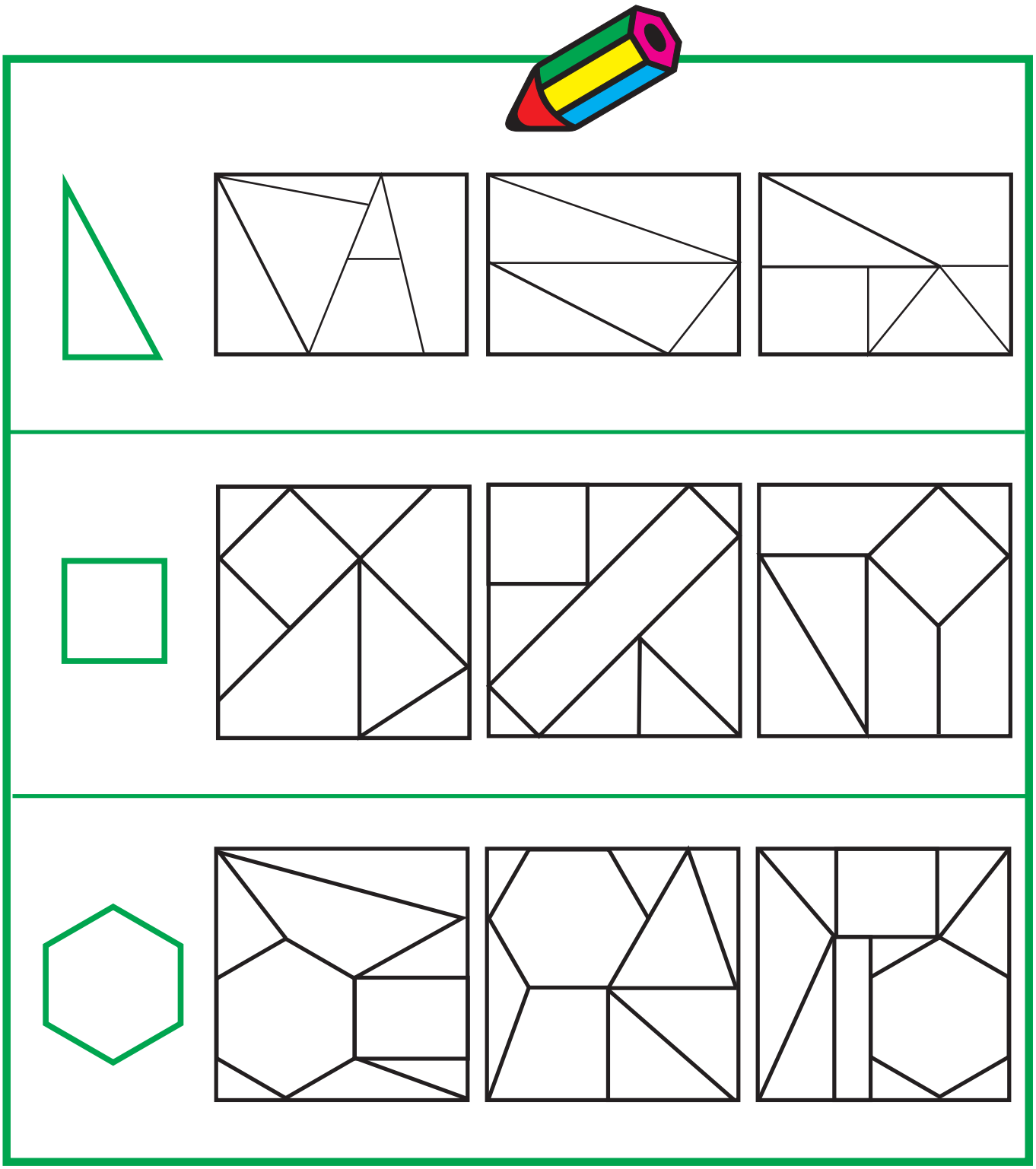

A sinistra di ogni fila vi è una figura che si chiama poligono (triangolo, quadrato, esagono). Trova questo poligono nelle diverse figure della fila e colorala. Attenzione: la parte da colorare può essere orientata in modo diverso dal modello.