FIGURE GEOMETRICHE

scheda 1

Osserva le 4 figure geometriche situate nelle 4 colonne. Devi ritagliare le **8 immagini** alla base della tabella. Ogni immagine va incollata nella colonna che indica la sua "forma geometrica".

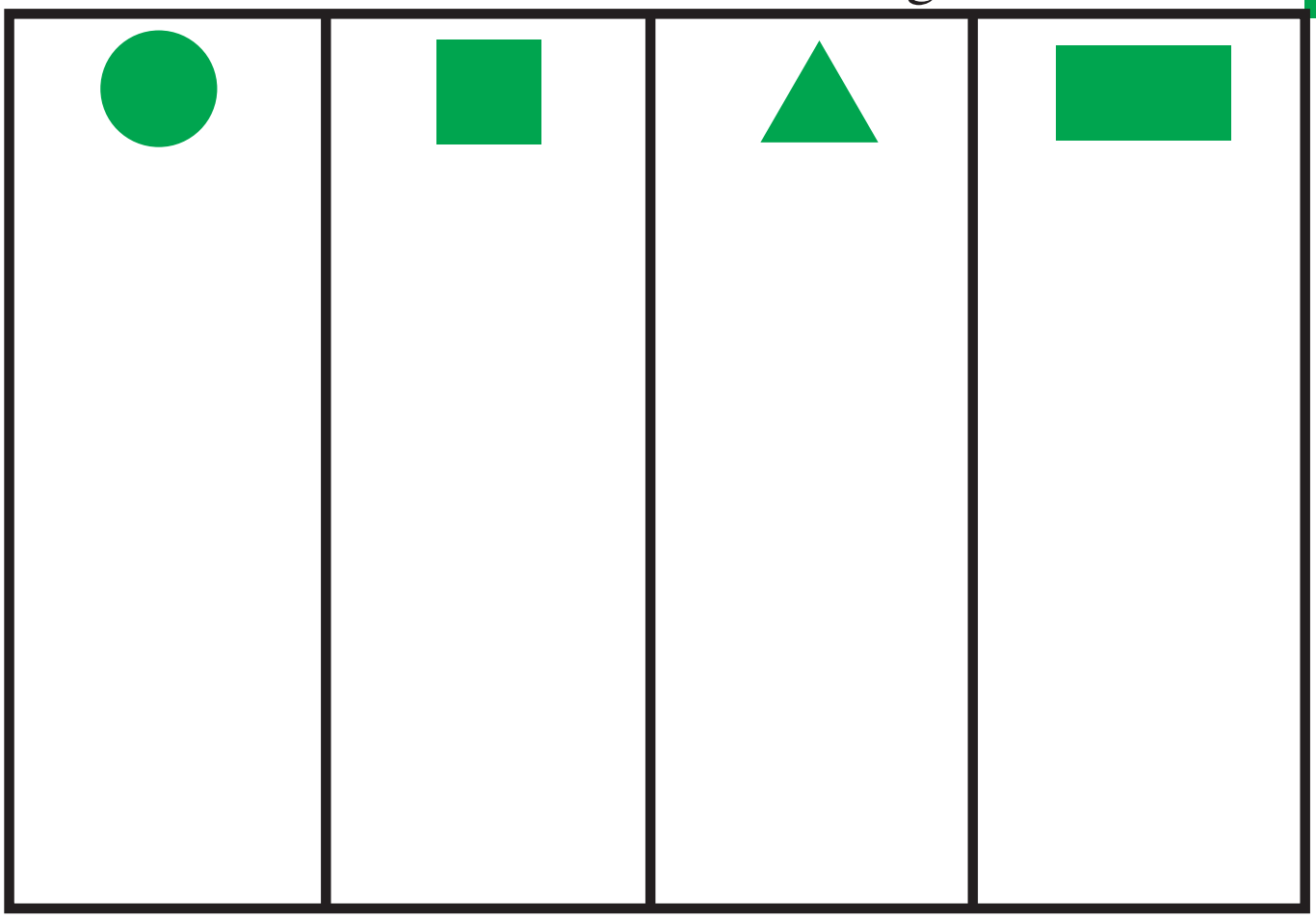

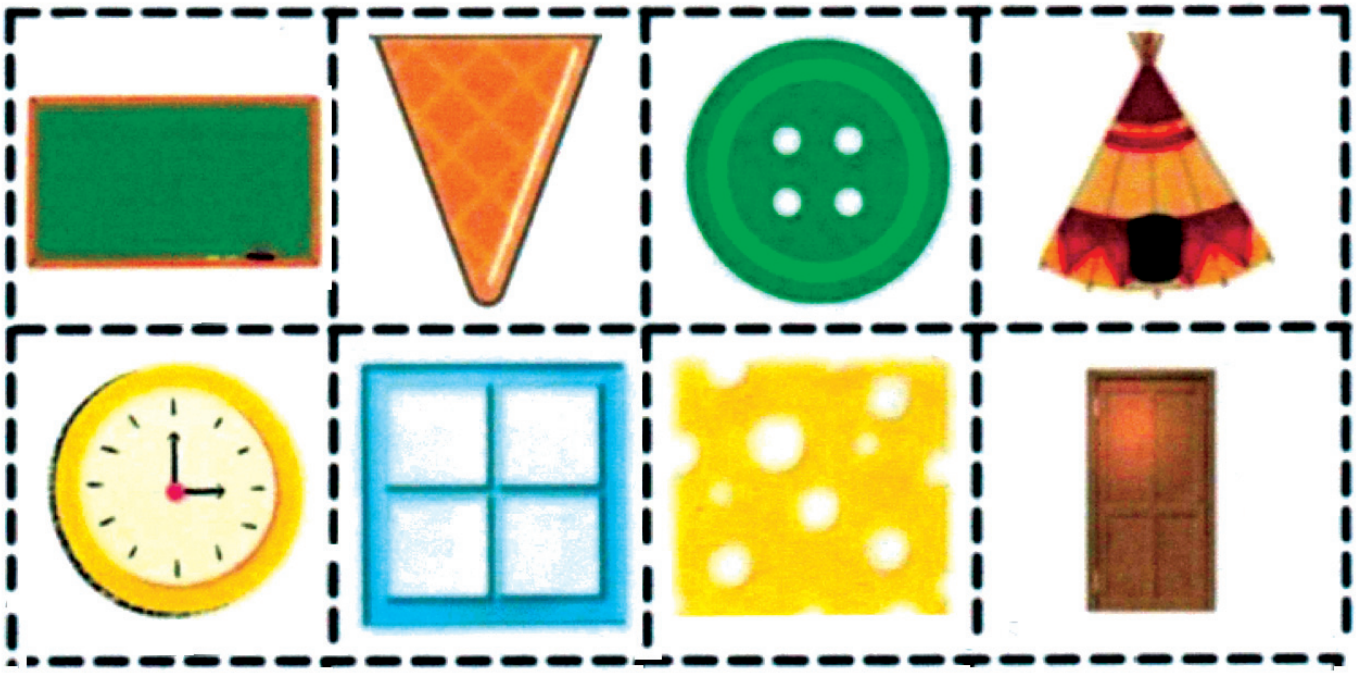

FIGURE GEOMETRICHE

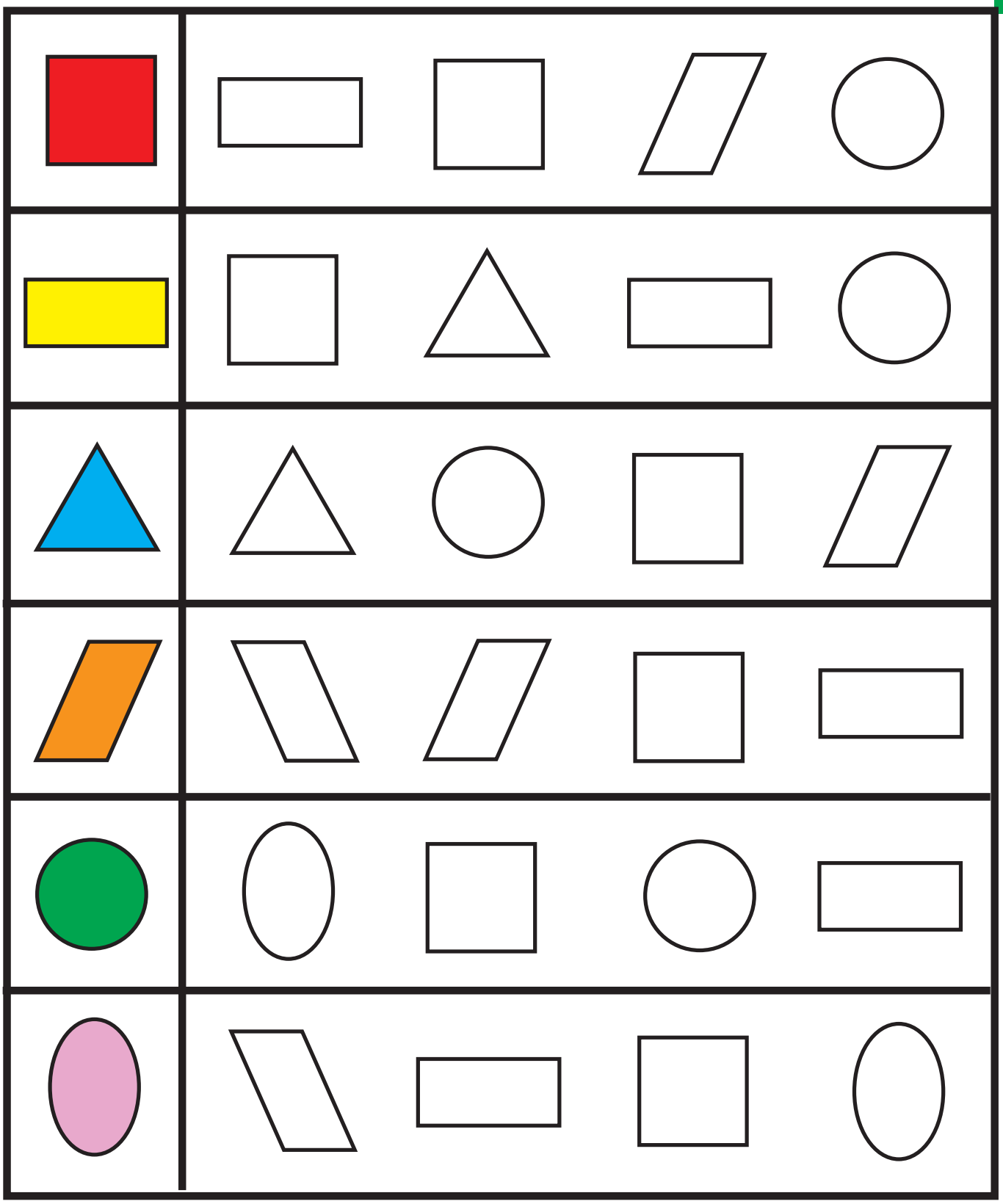

FIGURE GEOMETRICHE

Osserva la tabella. In ciascuna riga colora la figura geometrica che è indicata a sinistra.
Usa lo stesso colore della figura di sinistra.

scheda 2

Osserva le figure geometriche. Di alcune, che già conosci, devi scrivere il nome. Di altre il nome lo scriviamo noi. (Devi ricordare in particolare, dalla newsletter precedente, il nome delle *figure con 8 lati*).

scheda 3

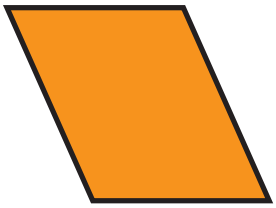 parallelogramma	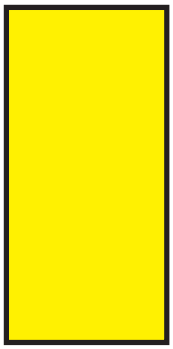	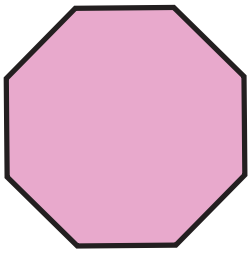 .....
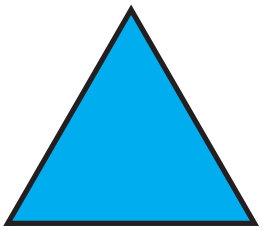	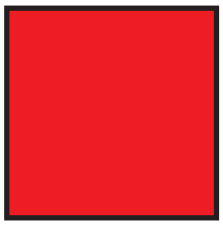	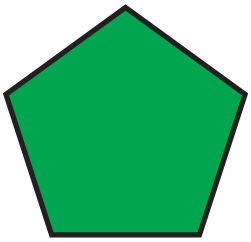 pentagono regolare
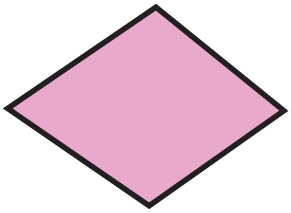 rombo	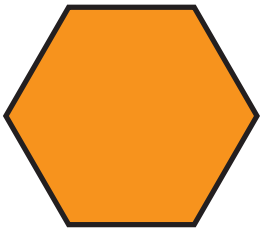 esagono regolare	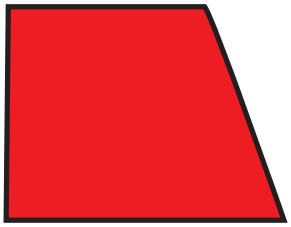 .....

FIGURE GEOMETRICHE

Anche in questa proposta devi ricordare ciò che è stato detto (nella newsletter precedente) sui lati *paralleli* e *incidenti*.

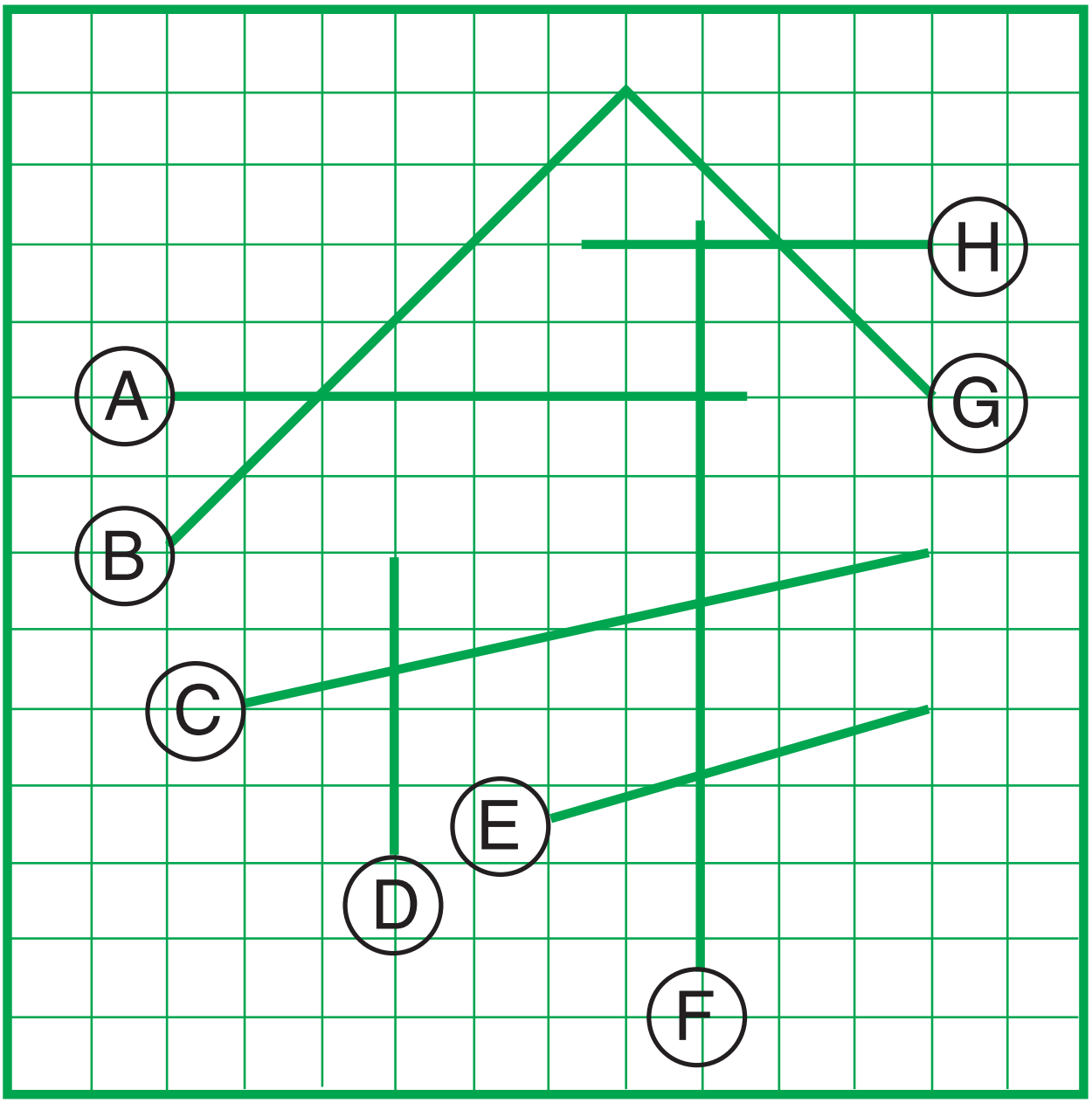

1) Quale lato è parallelo (//) al lato E ?.....

2) Quale lato è parallelo (//) al lato D ?.....

2) Quale lato è parallelo (//) al lato H ?.....

Scrivi tre (3) coppie di lati incidenti.

.....

FIGURE GEOMETRICHE

scheda 5

In ciascuna casella devi disegnare la figura geometrica richiesta

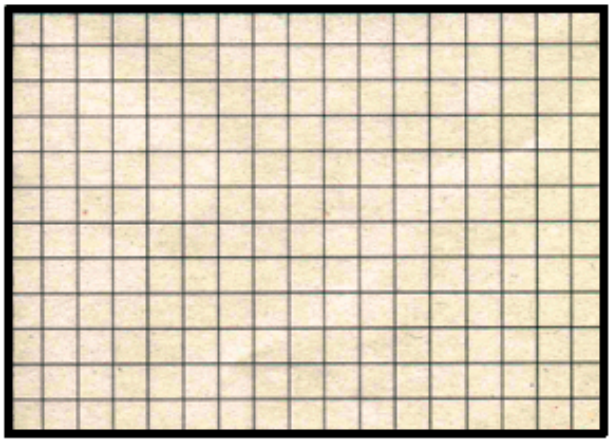

rettangolo

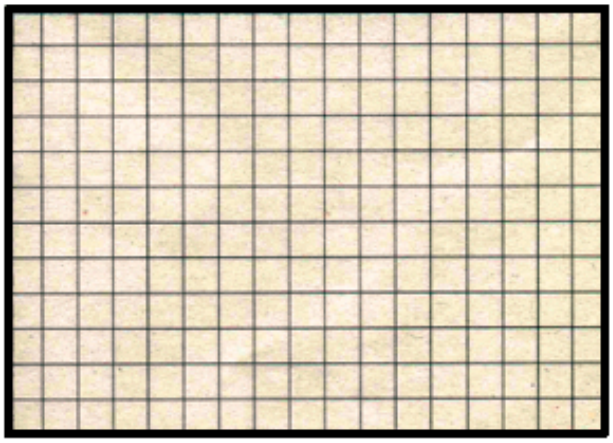

parallelogramma

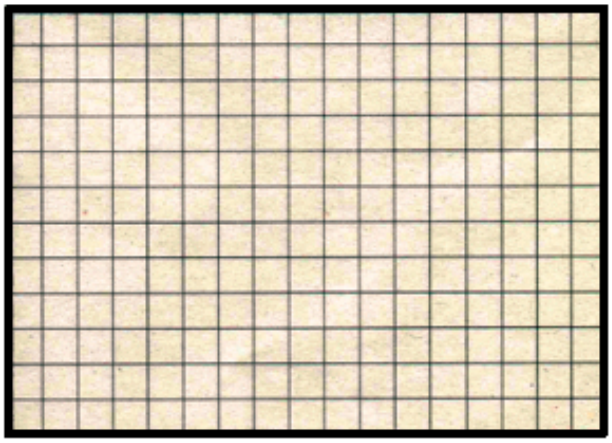

rombo

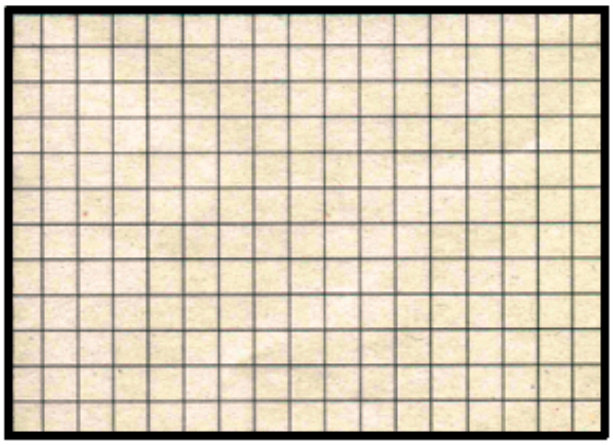

trapezio

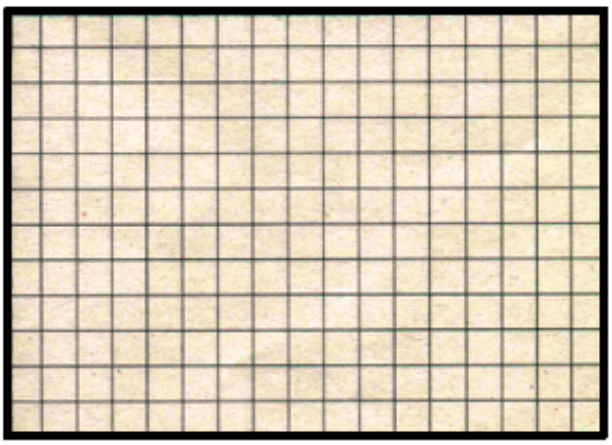

quadrato

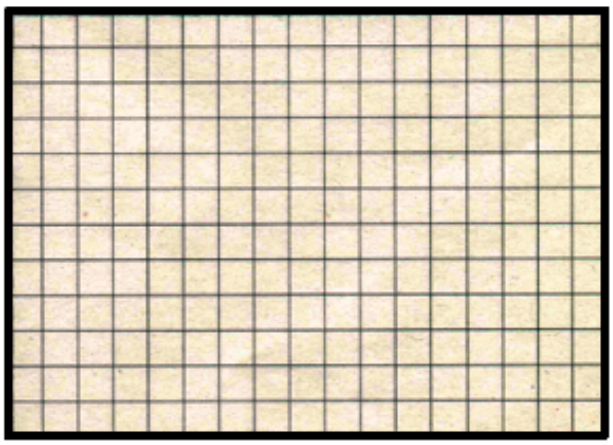

esagono regolare

FIGURE GEOMETRICHE

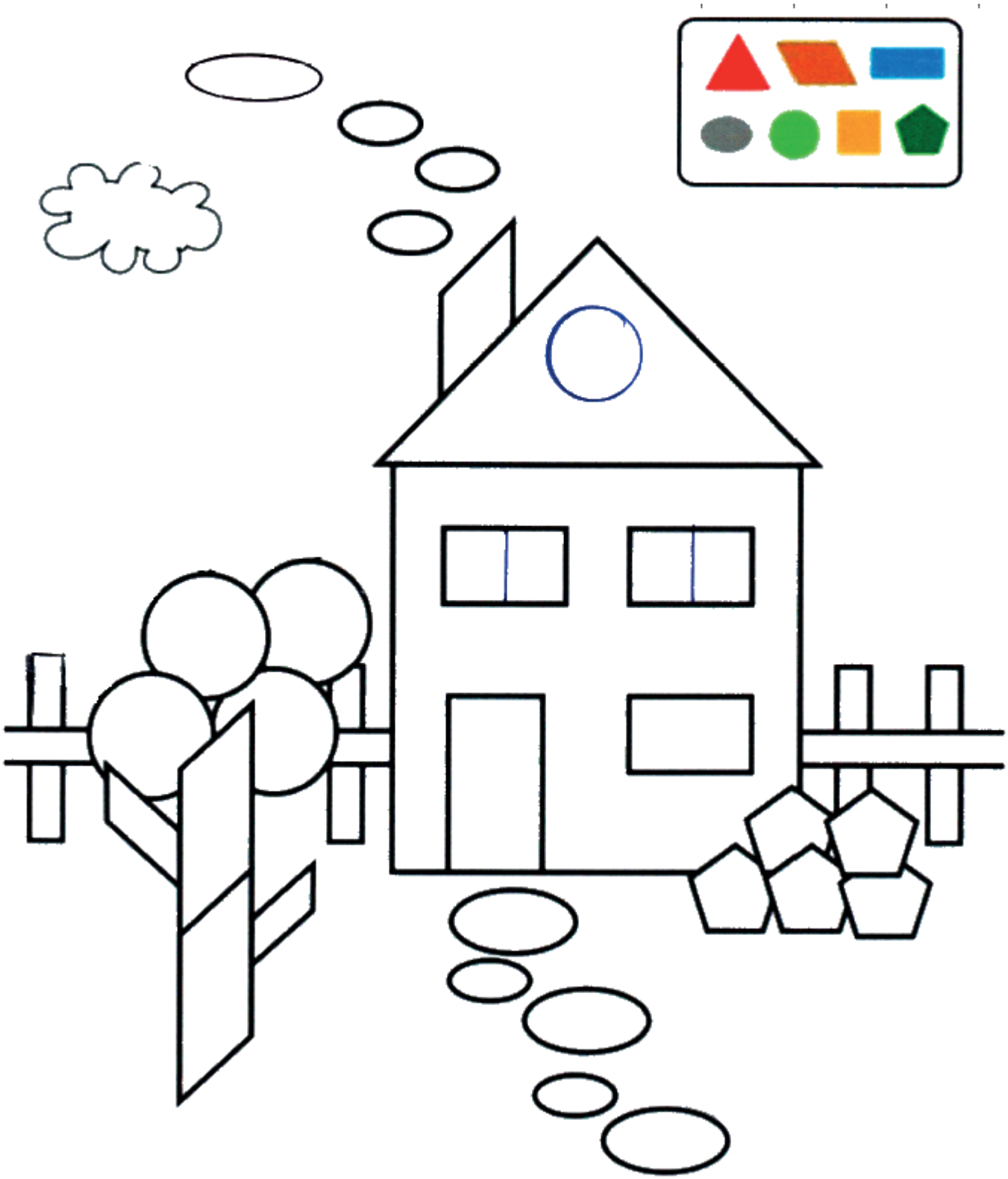

FIGURE GEOMETRICHE

Osserva l'immagine e colora secondo le istruzioni date nel riquadro.

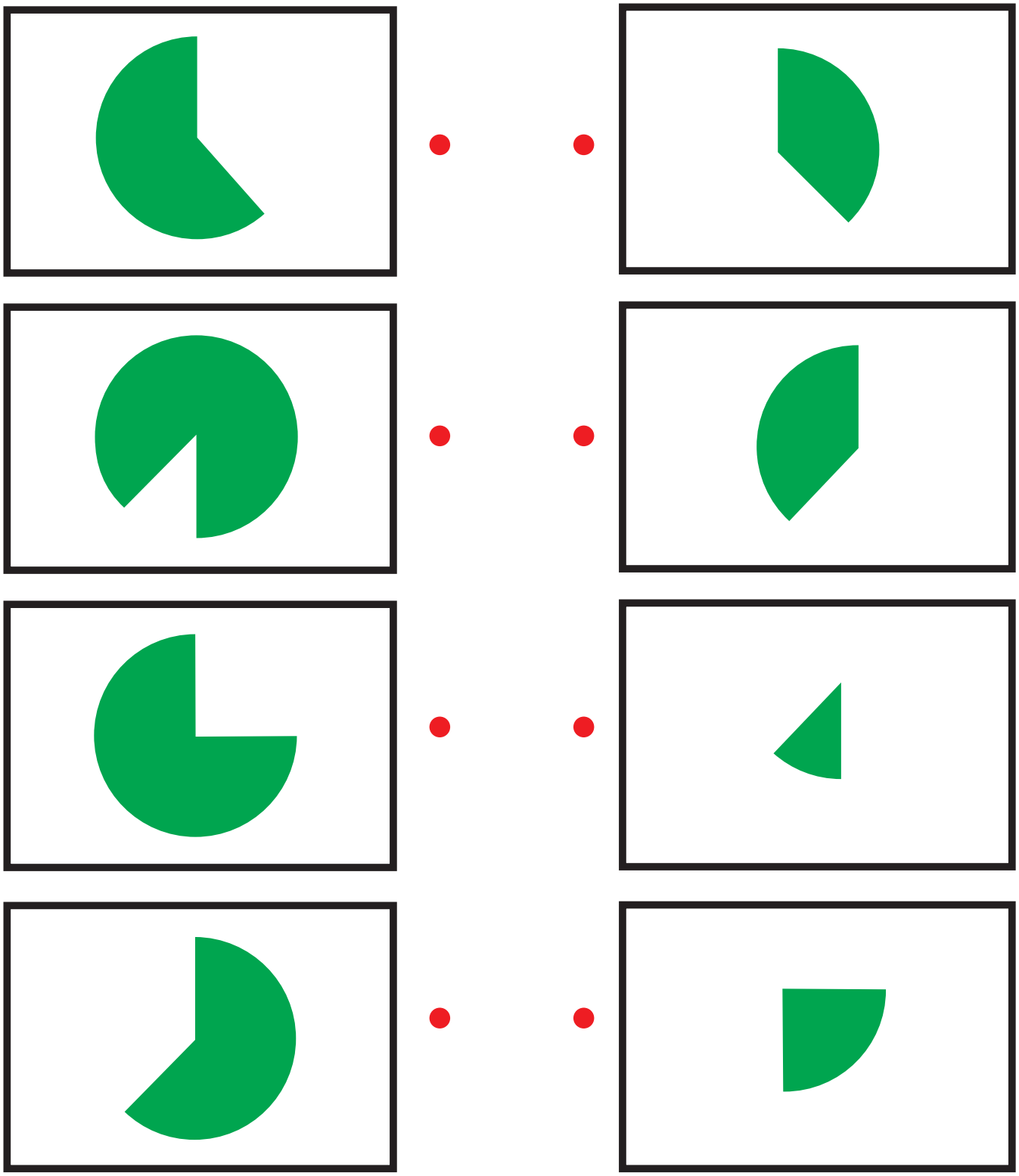

FIGURE GEOMETRICHE

Puoi osservare che a ciascun cerchio è stata tolta una parte. Devi collegare ciascuna figura di sinistra, con la “parte che” è stata tolta.

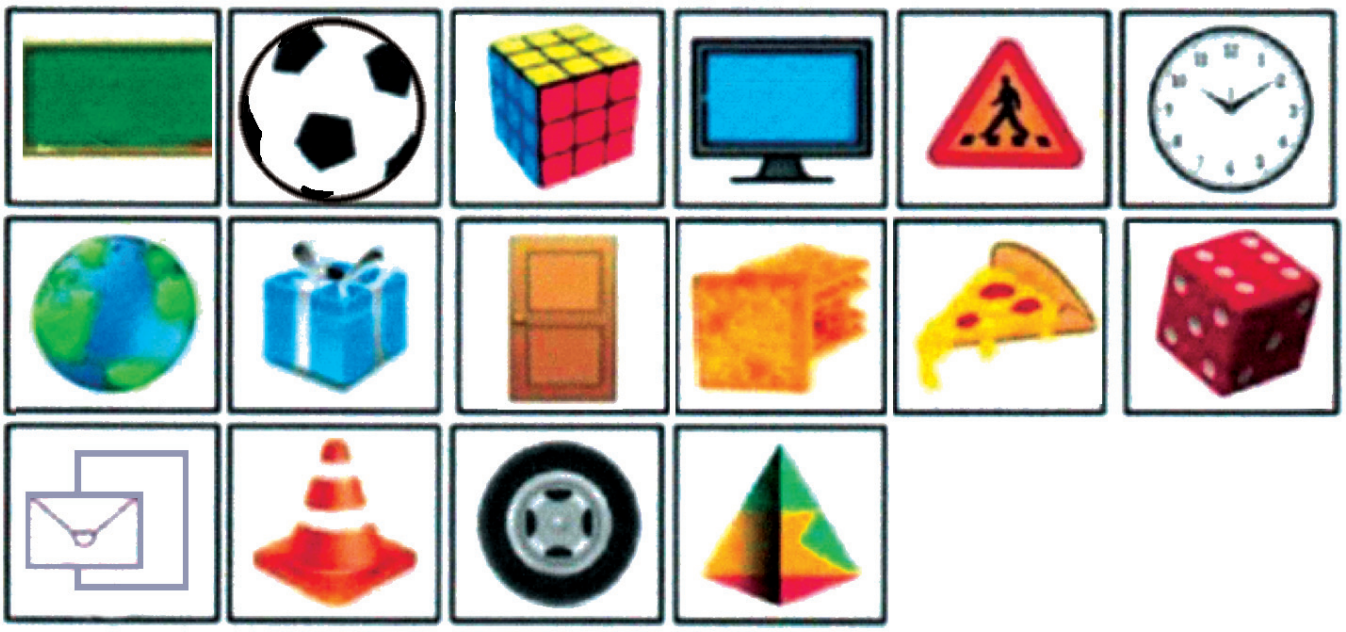

FIGURE GEOMETRICHE

Osserva le 4 figure geometriche situate nella prima colonna. Devi ritagliare le **16 immagini** alla base della tabella. Ogni immagine va incollata nella colonna che indica la sua "forma geometrica".

Le figure geometriche che hai visto finora, tranne cerchi e ovali, sono tutte **poligoni**.
I **poligoni** possono avere:

Tre lati	e si chiamano	**Triangoli**
Quattro lati	e si chiamano	**Quadrilateri**
Cinque lati	e si chiamano	**Pentagoni**
Sei lati	e si chiamano	**Esagoni**
Sette lati	e si chiamano	**Ettagoni**
Otto lati	e si chiamano	**Ottagoni**

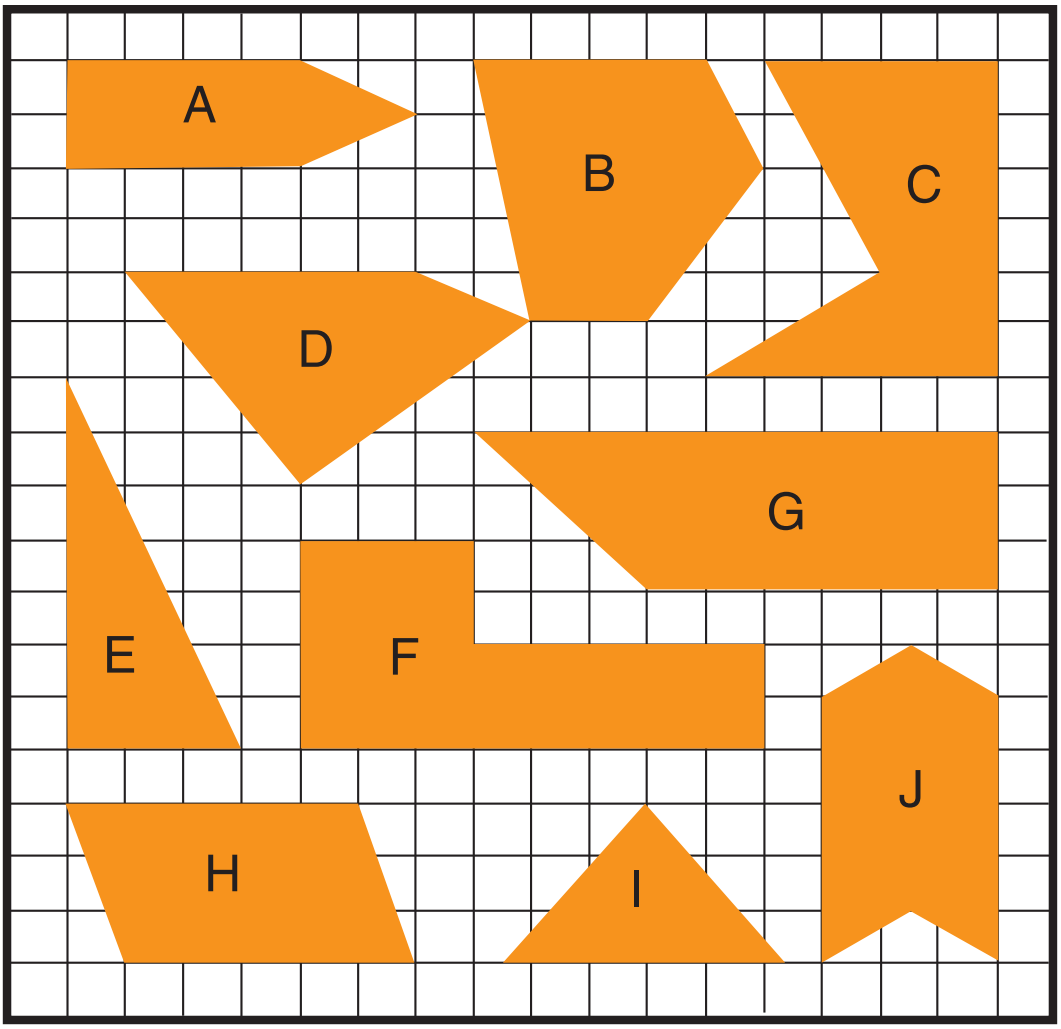

Osserva questi poligoni.

1) Quanti e quali sono gli ESAGONI ?.....

2) Quanti e quali sono i PENTAGONI ?.....

3) Quanti e quali sono i QUADRILATERI ?.....

4) Quanti e quali sono i TRIANGOLI ?.....