FIGURE, NUMERI, UGUALIANZE

scheda 1

Metti il numero giusto al posto del punto interrogativo (?)

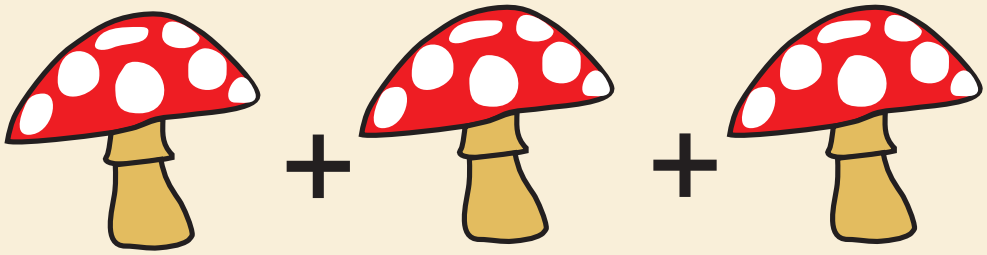

+ + = 60

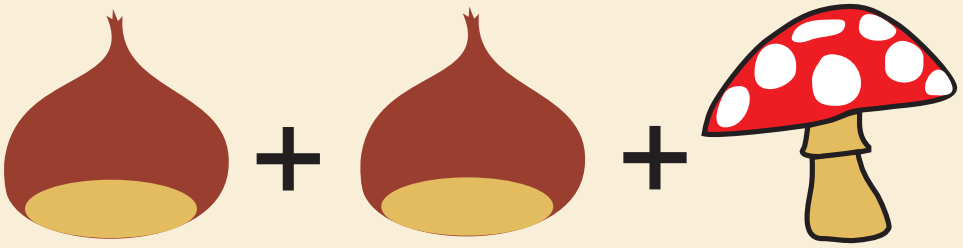

+ + = 40

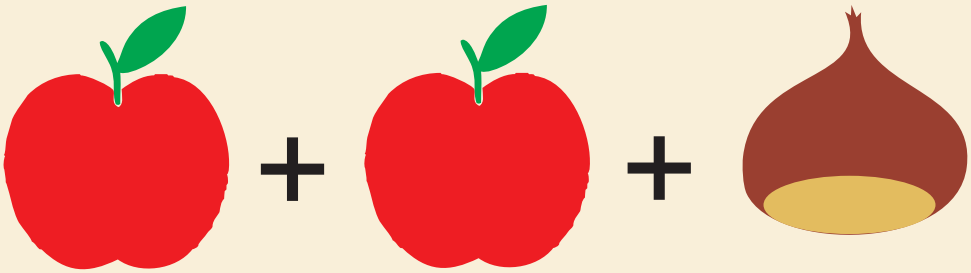

+ + = 26

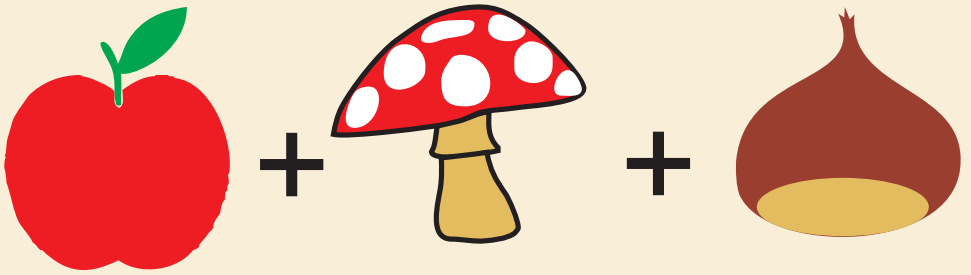

+ + = ?

FIGURE, NUMERI, UGUALIANZE

Metti il numero giusto al posto del punto interrogativo (?)

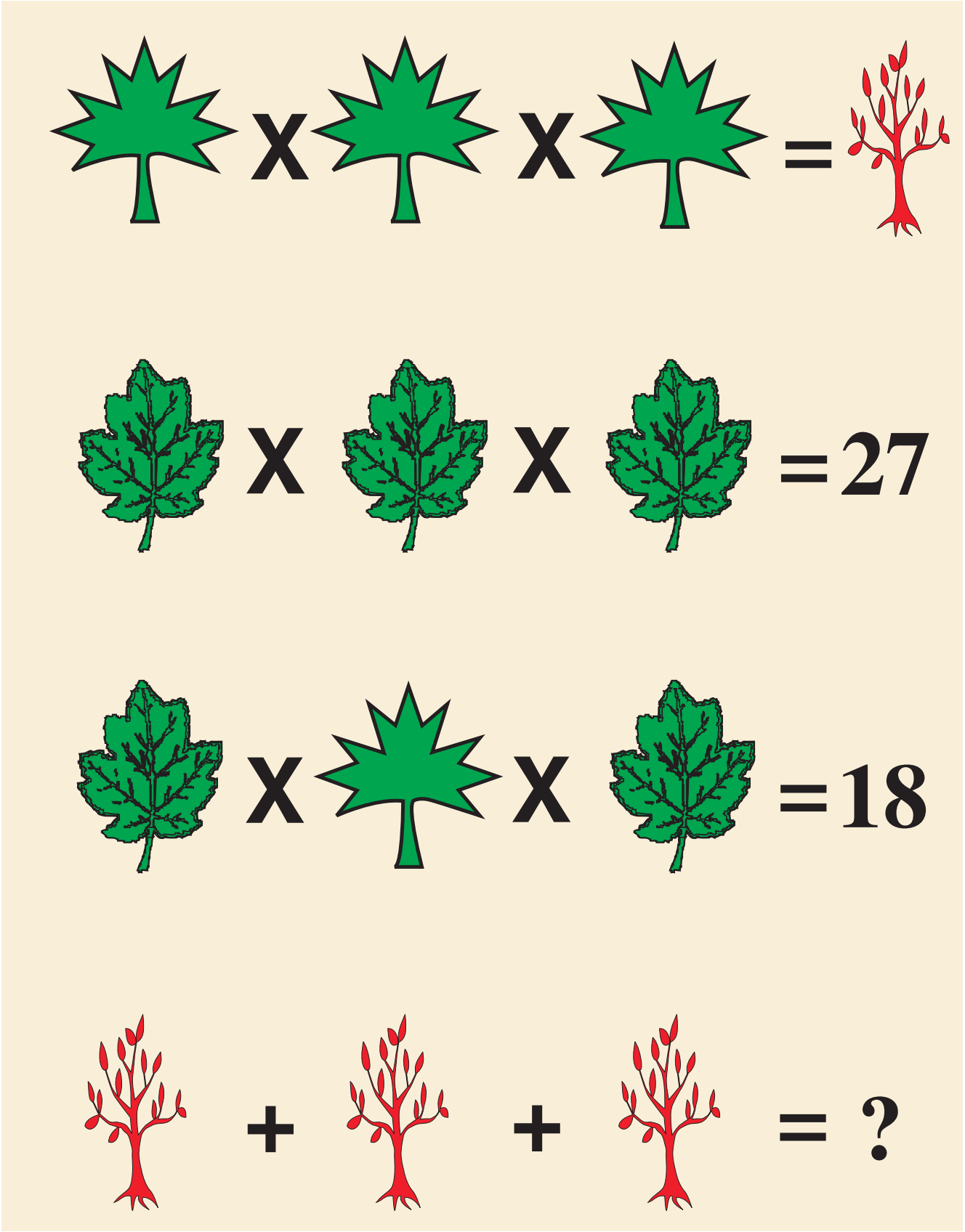

FIGURE, NUMERI, UGUALIANZE

Metti il numero giusto al posto del punto interrogativo (?).

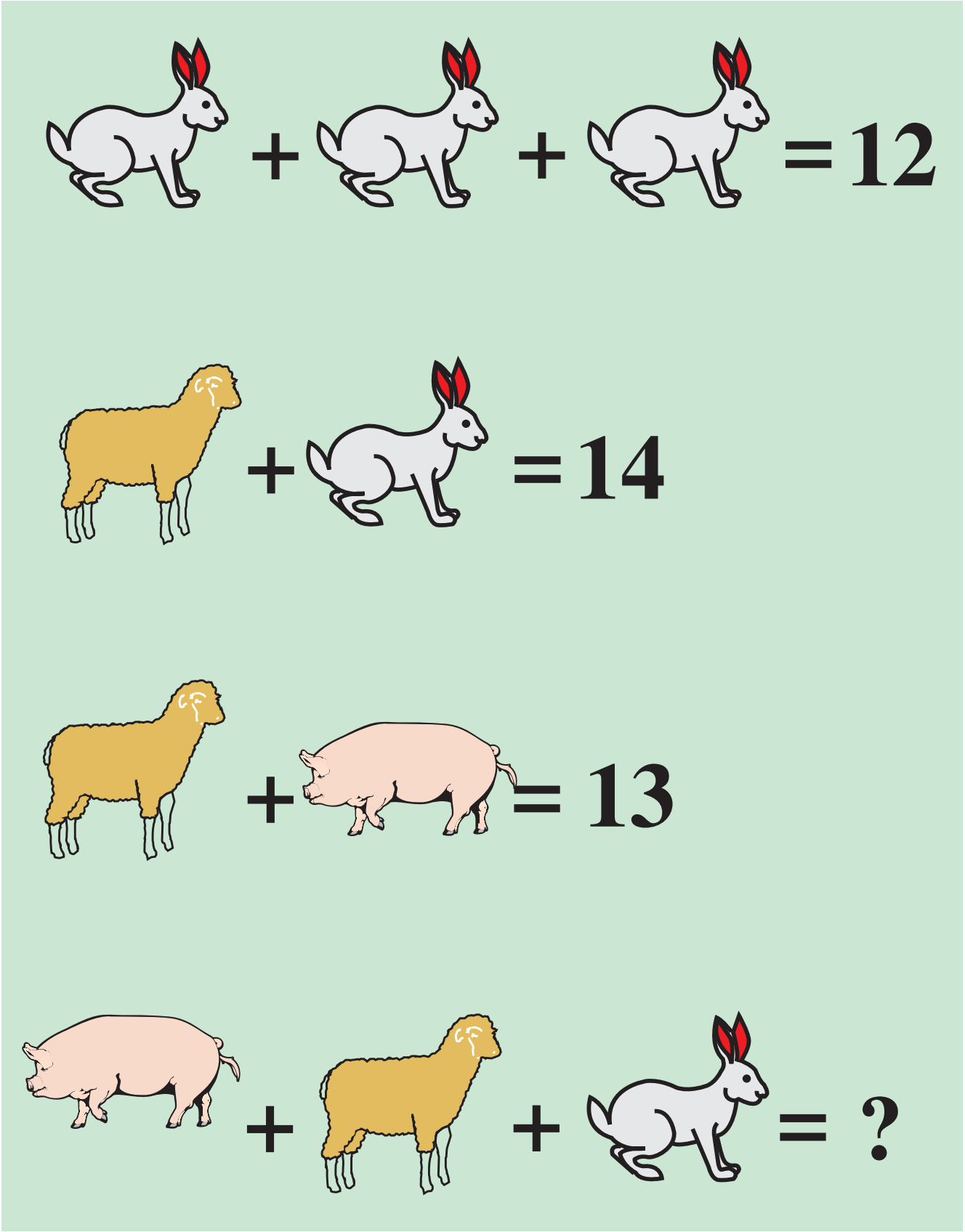

FIGURE, NUMERI, UGUALIANZE

Metti il numero giusto al posto del punto interrogativo (?)
ATTENZIONE! Ricorda che le moltiplicazioni si eseguono prima delle addizioni.

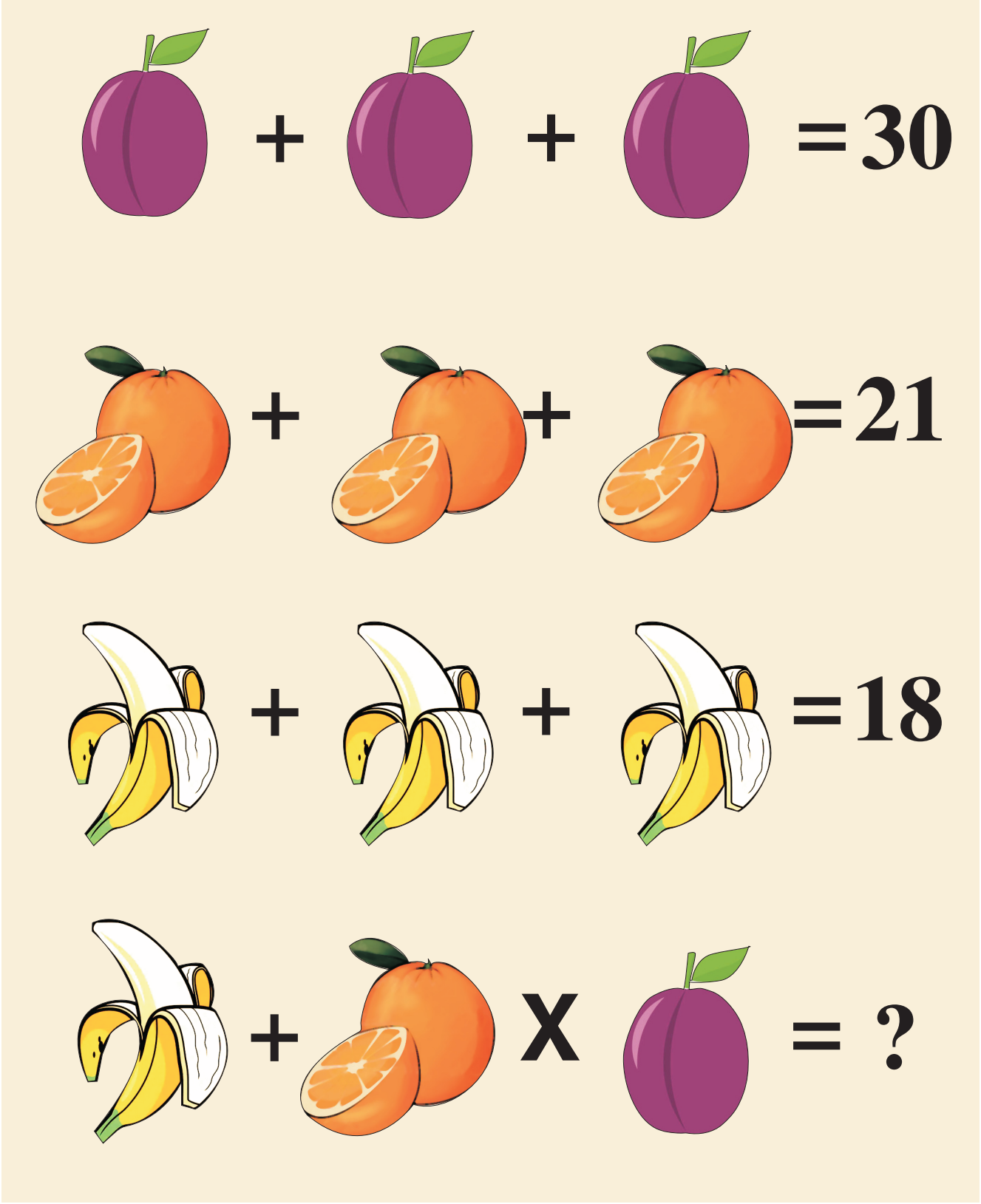

FIGURE, NUMERI, UGUALIANZE

Metti il numero giusto al posto del punto interrogativo (?)
ATTENZIONE! Ricorda che le moltiplicazioni si eseguono prima delle addizioni.

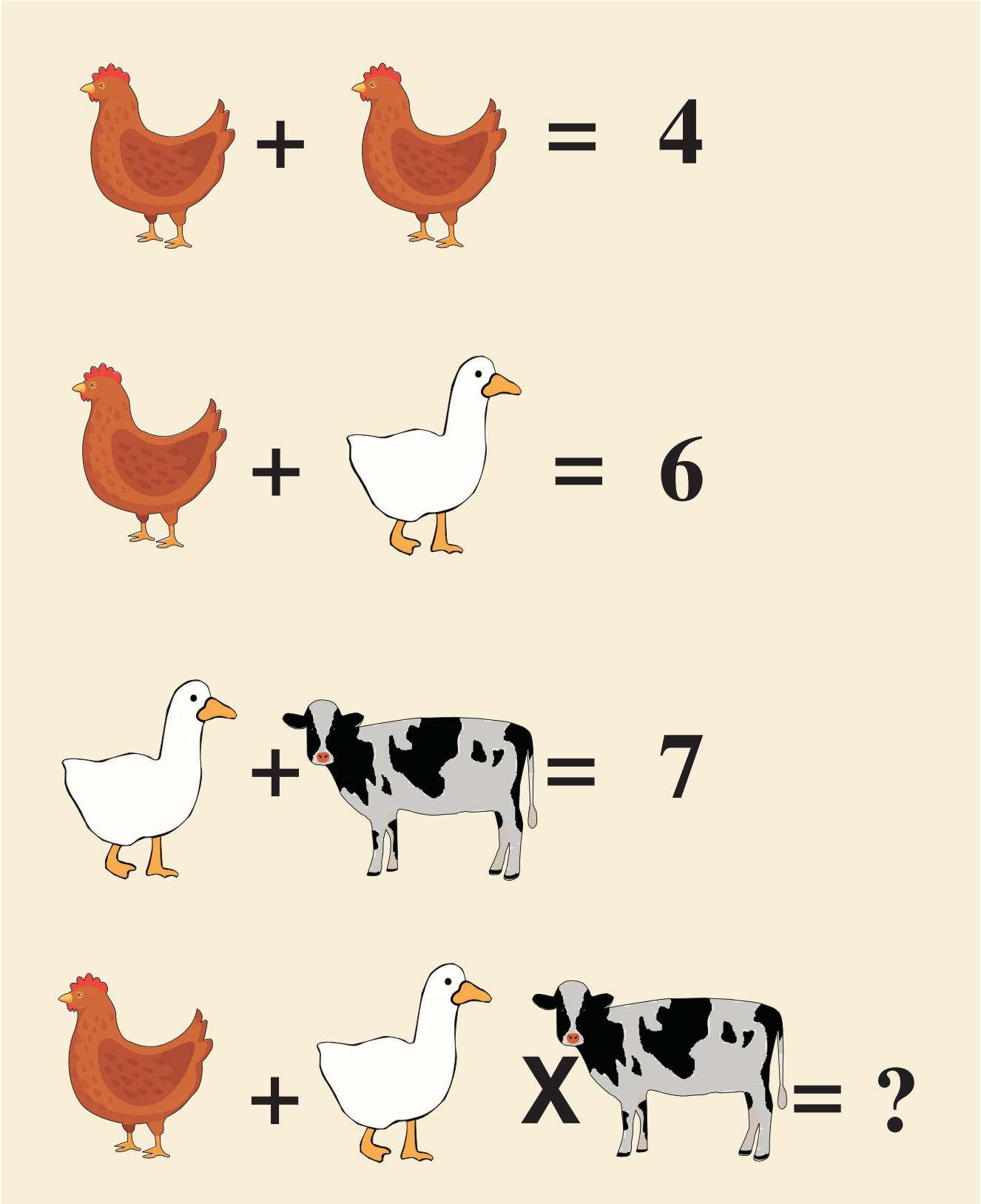